UNIVERSITY OF KERALA

Syllabus for B.Tech Electronics & Communication Engineering

2020 SCHEME

SEMESTER V

SEMESTER V

SEMESTER V

SLOT	COURSE NO.	COURSES	L-T-P	HOURS	CREDIT
A	ECT 301	LINEAR INTEGRATED CIRCUITS	3-1-0	4	4
B	ECT 303	DIGITAL SIGNAL PROCESSING	3-1-0	4	4
C	ECT 305	ANALOG AND DIGITAL COMMUNICATION	3-1-0	4	4
D	ECT 307	CONTROL SYSTEMS	3-1-0	4	4
E 1/2	HUT300	INDUSTRIAL ECONOMICS AND FOREIGN TRADE	3-0-0	3	3
	HUT310	MANAGEMENT FOR ENGINEERS	3-0-0	3	3
F	MCN301	DISASTER MANAGEMENT	2-0-0	2	--
S	ECL 331	ANALOG INTEGRATED CIRCUITSAND SIMULATION LAB	0-0-3	3	2
T	ECL 333	DIGITAL SIGNAL PROCESSING LAB	0-0-3	3	2
R/M/H	VAC	Remedial/Minor/Honours course	3-1-0	4**	4
		TOTAL		**27/31**	**23/27**

ECT301	LINEAR INTEGRATED CIRCUITS	CATEGORY	L	T	P	CREDITS
		PCC	3	1	0	4

Preamble: This course aims to develop the skill to design circuits using operational amplifiers and other linear ICs for various applications.

Prerequisite: EC202 Analog Circuits

Course Outcomes: After the completion of the course the student will be able to

CO 1	Understand Op Amp fundamentals and differential amplifier configurations
CO 2	Design operational amplifier circuits for various applications
CO 3	Design Oscillators and active filters using opamps
CO4	Explain the working and applications of timer, VCO and PLL ICs
CO5	Outline the working of Voltage regulator IC's and Data converters

Mapping of course outcomes with program outcomes

	PO 1	PO 2	PO 3	PO 4	PO 5	PO 6	PO 7	PO 8	PO 9	PO 10	PO 11	PO 12
CO 1	3	3	1	2								1
CO 2	3	3	2	2	2							1
CO 3	3	3	2	2	2							1
CO 4	3	3	1	2	2							1
CO 5	3	3	2	2	2							1

"The COs and CO- PO map shall be considered as suggestive only"

Assessment Pattern

Bloom's Category		Continuous Assessment Tests		End Semester Examination
		1	2	
Remember	K1	10	10	10
Understand	K2	30	30	60
Apply	K3	10	10	30
Analyse	K4			
Evaluate				
Create				

Mark distribution

Total Marks	CIE	ESE	ESE Duration
150	**50**	**100**	**3 hours**

Continuous Internal Evaluation Pattern:

Attendance	: 10 marks
Continuous Assessment Test (2 numbers)	: 25 marks
Assignment/Quiz/Course project	: 15 marks

End Semester Examination Pattern: There will be two parts; Part A and Part B. Part A contain 10 questions with 2 questions from each module, having 3 marks for each question. Students should answer all questions. Part B contains 2 questions from each module of which student should answer any one. Each question can have maximum 2 sub-divisions and carry 14 marks.

Course Level Assessment Questions

Course Outcome 1 (CO1): Analyze differential amplifier configurations.

1. Explain the working of BJT differential amplifiers.
2. Calculate the input resistance, output resistance, voltage gain and CMRR of differential amplifiers.
3. Explain the non-ideal parameters of differential amplifiers.
4. Derive CMRR, input resistance and output resistance of a dual input balanced output differential amplifier configuration.

Course Outcome 2 (CO2): Design operational amplifier circuits for various applications.

1. Design an op amp circuit to obtain an output voltage $V_0=-(2V_1+4V_2 + 3V_3)$
2. A 741C op-amp is used as an inverting amplifier with a gain of 50. The voltage gain vs frequency curve of 741C is flat upto 20kHz.What maximum peak to peak input signal can be applied without distorting the output?
3. With the help of a neat circuit diagram, derive the equation for the output voltage of an Instrumentation amplifier.
4. With the help of circuit diagrams and graphs, explain the working of a Full wave Precision rectifier.

Course Outcome 3 (CO3): Design active filters using opamps

1. Derive the design equations for a second order Butterworth active low passfilter.
2. Design a Notch filter to eliminate power supply hum (50 Hz).
3. Design a first order low pass filter at a cut-off frequency of 2kHz with a pass band gain of 3

Course Outcome 4 (CO4): Explain the working and applications of specialized ICs

1. With the help of internal diagram explain the monostable operation of timer IC 555. Draw the input and different output waveforms. Derive the equation for pulse width.
2. Explain the operation of Phase Locked Loop. What is lock range and capture range? Realize a summing amplifier to obtain a given output voltage.

3. Design a circuit to multiply the incoming frequency by a factor of 5 using 565 PLL.

Course Outcome 5 (CO5): Outline the working of Voltage regulator IC's and Data converters

1. What is the principle of operation of Dual slope ADC. Deduce the relationship between analogue input and digital output of the ADC.
2. Explain how current boosting is achieved using I.C 723
3. Explain the working of successive approximation ADC

SYLLABUS

Module 1:

Operational amplifiers(Op Amps): The 741 Op Amp, Block diagram, Ideal op-amp parameters, typical parameter values for 741, Equivalent circuit, Open loop configurations, Voltage transfer curve, Frequency response curve.

Differential Amplifiers: Differential amplifier configurations using BJT, DC Analysis- transfer characteristics; AC analysis- differential and common mode gains, CMRR, input and output resistance, Voltage gain. Constant current bias, constant current source; Concept of current mirror-the two transistor current mirror, Wilson and Widlar current mirrors.

Module 2:

Op-amp with negative feedback: General concept of Voltage Series, Voltage Shunt, current series and current shunt negative feedback, Op Amp circuits with voltage series and voltage shunt feedback, Virtual ground Concept; analysis of practical inverting and non-inverting amplifiers for closed loop gain, Input Resistance and Output Resistance.
Op-amp applications: Summer, Voltage Follower-loading effects, Differential and Instrumentation Amplifiers, Voltage to current and Current to voltage converters, Integrator, Differentiator, Precision rectifiers, Comparators, Schmitt Triggers, Log and antilog amplifiers.

Module 3:

Op-amp Oscillators and Multivibrators: Phase Shift and Wien-bridge Oscillators, Triangular and Sawtooth waveform generators, Astable and monostable multivibrators.
Active filters: Comparison with passive filters, First and second order low pass, High pass, Band pass and band reject active filters, state variable filters.

Module 4 :

Timer and VCO: Timer IC 555- Functional diagram, Astable and monostable operations;. Basic concepts of Voltage Controlled Oscillator and application of VCO IC LM566,
Phase Locked Loop – Operation, Closed loop analysis, Lock and capture range, Basic building blocks, PLL IC 565, Applications of PLL.

Module 5:

Voltage Regulators: Fixed and Adjustable voltage regulators, IC 723 – Low voltage and high voltage configurations, Current boosting, Current limiting, Short circuit and Fold-back protection.
Data Converters: Digital to Analog converters, Specifications, Weighted resistor type and R-2R Ladder type.
Analog to Digital Converters: Specifications, Flash type and Successive approximation type.

Text Books

1. Roy D. C. and S. B. Jain, Linear Integrated Circuits, New Age International, 3/e, 2010

Reference Books

1. DFranco S., Design with Operational Amplifiers and Analog Integrated Circuits, 3/e, Tata McGraw Hill, 2008
2. Gayakwad R. A., Op-Amps and Linear Integrated Circuits, Prentice Hall, 4/e, 2010
3. Salivahanan S. and V. S. K. Bhaaskaran, Linear Integrated Circuits, Tata McGraw Hill, 2008.
4. Botkar K. R., Integrated Circuits, 10/e, Khanna Publishers, 2010
5. C.G. Clayton, Operational Amplifiers, Butterworth & Company Publ. Ltd. Elsevier, 1971
6. David A. Bell, Operational Amplifiers & Linear ICs, Oxford University Press, 2nd edition,2010
7. R.F. Coughlin & Fredrick Driscoll, Operational Amplifiers & Linear Integrated Circuits,6th Edition, PHI,2001
8. Sedra A. S. and K. C. Smith, Microelectronic Circuits, 6/e, Oxford University Press, 2013.

Course Contents and Lecture Schedule

No	Topic	No. of Lectures
1	**Operational amplifiers**	**(9)**
1.1	The 741 Op Amp, Block diagram, Ideal op-amp parameters, typical parameter values for 741	1
1.2	Equivalent circuit, Open loop configurations, Voltage transfer curve, Frequency response curve.	1
1.3	Differential amplifier configurations using BJT, DC Analysis- transfer characteristics	2
1.4	AC analysis- differential and common mode gains, CMRR, input and output resistance, Voltage gain	2
1.5	Constant current bias and constant current source	1
1.6	Concept of current mirror, the two transistor current mirror Wilson and Widlar current mirrors.	2
2	**Op-amp with negative feedback and Op-amp applications**	**(11)**

2.1	General concept of Voltage Series, Voltage Shunt, current series and current shunt negative feedback	1
2.2	Op Amp circuits with voltage series and voltage shunt feedback, Virtual ground Concept	1
2.3	Analysis of practical inverting and non-inverting amplifier	2
2.4	Summer, Voltage Follower-loading effect	1
2.5	Differential and Instrumentation Amplifiers	1
2.6	Voltage to current and Current to voltage converters	1
2.7	Integrator, Differentiator	1
2.8	Precision rectifiers-half wave and full wave	1
2.9	Comparators, Schmitt Triggers	1
2.10	Log and antilog amplifier	1
3	**Op-amp Oscillators and Multivibrators**	**(10)**
3.1	Phase Shift and Wien-bridge Oscillators,	2
3.2	Triangular and Sawtooth waveform generators, Astable and monostable multivibrators	2
3.3	Comparison, design of First and second order low pass and High pass active filters	2
3.4	Design of Second Order Band pass and band reject filters	2
3.5	State variable filters	2
4	**Timer, VCO and PLL**	**(9)**
4.1	Timer IC 555- Functional diagram, Astable and monostable operations.	2
4.2	Basic concepts of Voltage Controlled Oscillator	1
4.3	Application of VCO IC LM566	2
4.4	PLL Operation, Closed loop analysis Lock and capture range.	2
4.5	Basic building blocks, PLL IC 565, Applications of PLL	2
5	**Voltage regulators and Data converters**	**(9)**
5.1	Fixed and Adjustable voltage regulators	1
5.2	IC 723 – Low voltage and high voltage configurations,	2
5.3	Current boosting, Current limiting, Short circuit and Fold-back protection.	2
5.4	Digital to Analog converters, Specifications, Weighted resistor type and R-2R Ladder type.	2
5.5	Analog to Digital Converters: Specifications, Flash type and Successive approximation type.	2

Assignment:

Assignment may be given on related innovative topics on linear IC, like Analog multiplier- Gilbert multiplier cell, variable trans-conductance technique, application of analog multiplier IC AD633., sigma delta or other types of ADC etc. At least one assignment should be simulation of opamp circuits on any circuit simulation software. The following simulations can be done in QUCS, KiCad or PSPICE.(The course instructor is free to add or modify the list)

1. Design and simulate a BJT differential amplifier. Observe the input and output signals. Plot the AC frequency response
2. Design and simulate Wien bridge oscillator for a frequency of 10 kHz. Run a transient simulation and observe the output waveform.
3. Design and implement differential amplifier and measure its CMRR. Plot its transfer characteristics.
4. Design and simulate non-inverting amplifier for gain 5. Observe the input and output signals. Run the ac simulation and observe the frequency response and 3− db bandwidth.
5. Design and simulate a 3 bit flash type ADC. Observe the output bit patterns and transfer characteristics
6. Design and simulate R − 2R DAC circuit.
7. Design and implement Schmitt trigger circuit for upper triggering point of +8 V and a lower triggering point of −4 V using op-amps.

Model Question

UNIVERSITY OF KERALA

FIFTH SEMESTER B.TECH DEGREE EXAMINATION, (**Model Question Paper)**

Course Code: ECT301

Program: Electronics and Communication Engineering
Course Name: Linear Integrated Circuits

Max. Marks: 100 Duration: 3 Hours

PART A

Answer ALL Questions. Each Carries 3 mark.

1. Draw and list the functions of 741 IC pins K1
2. Define slew rate with its unit. What is its effect at the output signal? K2
3. How the virtual ground is different from actual ground? K2
4. A differential amplifier has a common mode gain of 0.05 and difference mode gain of 1000.Calculate the output voltage for two signals V1 = 1mV and V2 = 0.9Mv K3
5. Design a non-inverting amplifier for a gain of 11 K3
6. Design a second order Butterworth Low Pass Filter with f_H= 2KHz K3
7. Draw the circuit of monostable multivibrator using opamp. K1
8. What is the principle of VCO?. K1
9. Mention 3 applications of PLL. K2
10. Define the following terms with respect to DAC (i)Resolution (ii)Linearity (iii) Full scale output voltage K2

    Differentiate between line and load regulations. K3

PART – B

Answer one question from each module; each question carries 14 marks.

	Module I			
11. a)	Derive CMRR, input resistance and output resistance of a dual input balanced output differential amplifier configuration.	7	CO1	K3
11. b)	What is the principle of operation of Wilson current mirror and its advantages? Deduce the expression for its current gain.	7	CO1	K2
	OR			
12.a)	Draw the equivalent circuit of an operational amplifier. Explain voltage transfer characteristics of an operational amplifier.	6	CO1	K3
12.b)	Explain the following properties of a practical opamp (i) Bandwidth (ii) Slew rate (iii) Input offset voltage (iv) Input offset current	8	CO1	K2
	Module II			

13. a)	Design a full wave rectifier to rectify an ac signal of 0.2V peak-to-peak. Explain its principle of operation.	7	CO2	K3
13. b)	Draw the circuit diagram of a differential instrumentation amplifier with a transducer bridge and show that the output voltage is proportional to the change in resistance.	7	CO2	K2
	OR			
14.a)	Derive the following characteristics of voltage shunt amplifier: i) Closed loop voltage gain ii)Input resistance iii) Output resistance iv)Bandwidth	7	CO2	K3
14.b)	Explain the working of an inverting Schmitt trigger and draw its transfer characteristics.	7	CO2	K2
	Moduel III			
15 a)	Derive the equation for frequency of oscillation (f0) of a Wein Bridge oscillator. Design a Wein Bridge oscillator for f0 = 1KHz.	7	CO3	K3
15 b)	Derive the equation for the transfer function of a first order wide Band Pass filter.	7	CO3	K3
	OR			
16a	Derive the design equations for a second order Butterworth active low pass filter.	7	CO3	K3
16b	Design a circuit to generate 1KHz triangular wave with 5V peak.	7	CO3	K3
	Module IV			
17 a)	Design a circuit to multiply the incoming frequency by a factor of 5 using 565 PLL.	8	CO4	K3
17 b)	With the help of internal diagram explain the monostable operation of timer IC 555. Draw the input and output waveforms. Derive the equation for pulse width.	6	CO4	K2
	OR			
18 a)	Design a monostable multi-vibrator for a pulse duration of 1ms using IC555.	7	CO4	K3
18 b)	Explain the operation of Phase Locked Loop. What is lock range and capture range?	7	CO4	K2
	Module V			
19 a)	Explain the working of R-2R ladder type DAC. In a 10 bit DAC, reference voltage is given as 15V. Find analog output for digital input of 1011011001.	7	CO5	K2
19 b)	Explain how short circuit, fold back protection and current boosting are done using IC723 voltage regulator.	7	CO5	K2
	OR			
20 a)	With a functional diagram, explain the principle of operation of Successive approximation type ADC.	7	CO5	K2
20 b)	With a neat circuit diagram, explain the operation of a 3-bit flash converter.	7	CO5	K2

ECT303	DIGITAL SIGNAL PROCESSING	CATEGORY	L	T	P	CREDIT
		PCC	3	1	0	4

Preamble: This course aims to provide an understanding of the principles, algorithms and applications of DSP.

Prerequisite: ECT 204 Signals and systems

Course Outcomes: After the completion of the course the student will be able to

CO 1	State and prove the fundamental properties and relations relevant to DFT and solve basic problems involving DFT based filtering methods
CO 2	Compute DFT and IDFT using DIT and DIF radix-2 FFT algorithms
CO 3	Design linear phase FIR filters and IIR filters for a given specification
CO 4	Illustrate the various FIR and IIR filter structures for the realization of the given system function
CO5	Explain the basic multi-rate DSP operations decimation and interpolation in both time and frequency domains using supported mathematical equations
CO6	Explain the architecture of DSP processor (TMS320C67xx) and the finite word length effects

Mapping of course outcomes with program outcomes

	PO 1	PO 2	PO 3	PO 4	PO 5	PO 6	PO 7	PO 8	PO 9	PO 10	PO 11	PO 12
CO 1	3	3	2		2							2
CO 2	3	3	3		3							2
CO 3	3	3	3		3							2
CO 4	3	3	2		3							2
CO5	2	2	2		2							2
CO6	2	2	-		-							2

"The COs and CO- PO map shall be considered as suggestive only"

Assessment Pattern

Bloom's Category		Continuous Assessment Tests		End Semester Examination
		1	2	
Remember	K1	10	10	10
Understand	K2	20	20	30
Apply	K3	20	20	60
Analyse	K4			
Evaluate				
Create				

Mark distribution

Total Marks	CIE	ESE	ESE Duration
150	50	100	3 hours

Continuous Internal Evaluation Pattern:

Attendance : 10 marks
Continuous Assessment Test (2 numbers) : 25 marks
Assignment/Quiz/Course project : 15 marks

End Semester Examination Pattern: There will be two parts; Part A and Part B. Part A contain 10 questions with 2 questions from each module, having 3 marks for each question. Students should answer all questions. Part B contains 2 questions from each module of which student should answer any one. Each question can have maximum 2 sub-divisions and carry 14 marks.

Course Level Assessment Questions

CO1: State and prove the fundamental properties and relations relevant to DFT and solve basic problems involving DFT based filtering methods

1. Determine the N-point DFT X(k) of the N point sequences given by (i) x1(n)=sin(2πn/N) n/N) (ii) x2(n)=$\cos^2$(2πn/N) n/N)
2. Show that if x(n) is a real valued sequence, then its DFT X(k) is also real and even

CO2: Compute DFT and IDFT using DIT and DIF radix-2 FFT algorithms

1. Find the 8 point DFT of a real sequence x(n)={1,2,2,2,1,0,0,0,0} using Decimation in frequency algorithm?
2. Find out the number of complex multiplications require to perform an 1024 point DFT using(i)direct computation and (ii) using radix 2 FFT algorithm?

CO3: Design linear phase FIR filters and IIR filters for a given specification

1. Design a linear phase FIR filter with order M=15 and cut-off frequency πn/N) /6 .Use a Hanning Window.
2. Design a low pass digital butter-worth filter using bilinear transformation for the given specifications. Passband ripple ≤1dB, Passband edge:4kHz, Stopband Attenuation:≥40 dB, Stopband edge:6kHz, Sampling requency:24 kHz

CO4: Illustrate the various FIR and IIR filter structures for the realization of the given system function

1. Obtain the direct form II and transpose structure of the filter whose transfer function is given below.

$$H(z)=\frac{0.44\ z^2+0.362\ z+0.02}{z^3+.4\ z^2+.18\ z-0.2}$$

2. Realize an FIR system with the given difference equation y(n)=x(n)-0.5x(n-1)+0.25x(n-2)+0.5x(n-3)-0.4x(n-4)+0.2x(n-5)

CO5: Explain the basic multi-rate DSP operations decimation and interpolation in both time and frequency domains using supported mathematical equations

1. Derive the frequency domain expression of the factor of 2 up-sampler whose input is given by x(n) and transform by X(k)?
2. Bring out the role of an anti-imaging filter in a sampling rate converter?

CO6: Explain the architecture of DSP processor TMS320C67xx and the finite word length effects

1. Derive the variance of quantization noise in an ADC with step size Δ, assuming uniformly distributed quantization noise with zero mean ?
2. Bring out the architectural features of TMS320C67xx digital signal processor?

SYLLABUS

Module 1

Basic Elements of a DSP system, Typical DSP applications, Finite-length discrete transforms, Orthogonal transforms – The Discrete Fourier Transform: DFT as a linear transformation (Matrix relations), Relationship of the DFT to other transforms, IDFT, Properties of DFT and examples. Circular convolution, Linear Filtering methods based on the DFT, linear convolution using circular convolution, Filtering of long data sequences, overlap save and overlap add methods, Frequency Analysis of Signals using the DFT (concept only required)

Module 2

Efficient Computation of DFT: Fast Fourier Transform Algorithms-Radix-2 Decimation in Time and Decimation in Frequency FFT Algorithms, IDFT computation using Radix-2 FFT Algorithms, Application of FFT Algorithms, Efficient computation of DFT of Two Real Sequences and a 2N-Point Real Sequence

Module 3

Design of FIR Filters - Symmetric and Anti-symmetric FIR Filters, Design of linear phase FIR filters using Window methods, (rectangular, Hamming and Hanning) and frequency sampling method, Comparison of design methods for Linear Phase FIR Filters. Design of IIRDigital Filters from Analog Filters (Butterworth), IIR Filter Design by Impulse Invariance, and Bilinear Transformation, Frequency Transformations in the Analog and Digital Domain.

Module 4

Structures for the realization of Discrete Time Systems - Block diagram and signal flow graph representations of filters, FIR Filter Structures: Linear structures, Direct Form, CascadeForm, IIR Filter Structures: Direct Form, Transposed Form, Cascade Form and Parallel Form, Computational Complexity of Digital filter structures. Multi-rate Digital Signal Processing:

Decimation and Interpolation (Time domain and Frequency Domain Interpretation),
Anti- aliasing and anti-imaging filter.

Module 5

Computer architecture for signal processing: Harvard Architecture, pipelining, MAC, Introduction to TMS320C67xx digital signal processor, Functional Block Diagram.
Finite word length effects in DSP systems: Introduction (analysis not required), fixed-point and floating-point DSP arithmetic, ADC quantization noise, Finite word length effects in IIRdigital filters: coefficient quantization errors. Finite word length effects in FFT algorithms: Round off errors

Text Books

1. Proakis J. G. and Manolakis D. G., Digital Signal Processing, 4/e, Pearson Education, 2007
2. Alan V Oppenheim, Ronald W. Schafer ,Discrete-Time Signal Processing, 3rd Edition , Pearson ,2010

3. Mitra S. K., Digital Signal Processing: A Computer Based Approach, 4/e McGraw Hill (India) 2014

Reference Books

4. Ifeachor E.C. and Jervis B. W., Digital Signal Processing: A Practical Approach, 2/e Pearson Education, 2009.
5. Lyons, Richard G., Understanding Digital Signal Processing, 3/e. Pearson Education India, 2004.
6. Salivahanan S, Digital Signal Processing,4e, Mc Graw –Hill Education New Delhi, 2019
7. Chassaing, Rulph., DSP applications using C and the TMS320C6x DSK. Vol. 13. John Wiley & Sons, 2003.
8. Vinay.K.Ingle, John.G.Proakis, Digital Signal Processing: Bookware Companion Series,Thomson,2004
9. Chen, C.T., "Digital Signal Processing: Spectral Computation & Filter Design", Oxford Univ. Press, 2001.
10. Monson H Hayes, "Schaums outline: Digital Signal Processing", McGraw HillProfessional, 1999

Course Contents and Lecture Schedule

No.	Topic	No. of Lectures
1	**Module 1**	
1.1	Basic Elements of a DSP system, Typical DSP applications, Finite length Discrete transforms, Orthogonal transforms	1
1.2	The Discrete Fourier Transform: DFT as a linear transformation(Matrix relations),	1
1.3	Relationship of the DFT to other transforms, IDFT	1
1.4	Properties of DFT and examples ,Circular convolution	2
1.5	Linear Filtering methods based on the DFT- linear convolution using circular convolution, Filtering of long data sequences, overlap save and overlap add methods,	3
1.6	Frequency Analysis of Signals using the DFT(concept only required)	1
2	**Module 2**	
2.1	Efficient Computation of DFT: Fast Fourier Transform Algorithms	1
2.2	Radix-2 Decimation in Time and Decimation in Frequency FFT Algorithms	4
2.3	IDFT computation using Radix-2 FFT Algorithms	2
2.4	Application of FFT Algorithms-Efficient computation of DFT of Two Real Sequences and a 2N-Point Real Sequence	1
3	**Module 3**	

3.1	Design of FIR Filters- Symmetric and Anti-symmetric FIR Filters, Design of linear phase FIR filters using Window methods, (rectangular, Hamming and Hanning)	4
3.2	Design of linear phase FIR filters using frequency sampling Method, Comparison of Design Methods for Linear Phase FIR Filters	2
3.3	Design of IIR Digital Filters from Analog Filters, (Butterworth), IIR Filter Design by Impulse Invariance	3
3.4	IIR Filter Design by Bilinear Transformation	2
3.5	Frequency Transformations in the Analog and Digital Domain.	1
4	**Module 4**	
4.1	Structures for the realization of Discrete Time Systems- Block diagram and signal flow graph representations of filters	2
4.2	FIR Filter Structures: (Linear structures), Direct Form Cascade Form	,2
4.3	IIR Filter Structures: Direct Form, Cascade Form and Parallel Form	3
4.3	Computational Complexity of Digital filter structures.	1
4.4	Multi-rate Digital Signal Processing: Decimation and Interpolation (Time domain and Frequency Domain Interpretation), Anti-aliasing and anti-imaging filter.	3
5	**Module 5**	
5.1	Computer architecture for signal processing : Harvard Architecture, pipelining, MAC, Introduction to TMS320C67xx digital signal processor ,Functional Block Diagram	3
5.2	Finite word length effects in DSP systems: Introduction (analysis not required), fixed-point and floating-point DSP arithmetic, ADC quantization noise,	3
5.3	Finite word length effects in IIR digital filters: coefficient quantization errors.	2
5.4	Finite word length effects in FFT algorithms: Round off errors	1

Simulation Assignments

The following simulations to be done in Scilab/ Matlab/ LabView/GNU Octave:

1. Consider a signal given by x(n)=[1,1,1,1].
   1. Compute the DTFT of the given sequence and plot its magnitude and phase
   2. Compute the 4 point DFT of the above signal and plot its magnitude and phase
   3. Compare the above plots and obtain the relationship?
2. Zero pad the sequence x(n) by 4 and compute the 8 point DFT and find the corresponding magnitude and phase plots. Compare the spectra with that in (b) and comment on it.
3. The first five values of the 8 point DFT of a real valued sequence x(n) are given by {0.25, 0.125-j0.3, 0, 0.125-j0.06, 0.5}. Determine the DFT of each of the following sequences using properties. Hint :IDFT may not be computed.
   1. x1(n)=x((2-n))8
   2. $x3(n)=x^2(n)$
   3. $x4(n)=x(n)e^{j\pi n/N)}$ in/4
4. a) Develop a function to implement the over-lap add method using circular convolution operation. The format should be function [y]=overlappadd(x,h,N), where y is the output sequence, x is the input sequence and N is the block -length>=2*Length(h)-1.
   1. Incorporate the radix-2 FFT implementation in the above function to obtain a high speed overlap add block convolution routine. Choose N=8. Hint :choose $N=2^k$
5.

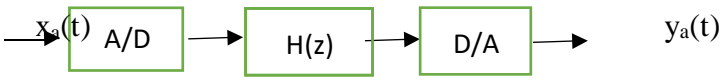

Design a low pass digital filter to be used in the given structure

to satisfy the following requirements. Sampling rate of 8000samples/second, Pass band edge of 1500Hz with a ripple of 3dB, Stopband edge of 2000Hz with attenuation of 40 dB, Equiripple passband but monotonic stopband. (Use impulse invariance technique)

1. Choose T=1 s for impulse invariance and determine the system function H(z) in parallel form.Plot the log-magnitude response in dB and impulse response h(n)
2. Choose T=1/8000 s and repeat the same procedure. Compare this design with that in (a) and comment on the effect of T on the impulse invariant design?

6. A filter is described by the following difference equation:

$$16y(n)+12y(n-1)+2y(n-2)-4y(n-3)-y(n-4)=x(n)-3x(n-1)+11x(n-2)-27x(n-3)+18x(n-4)$$

1. Determine the Direct form filter structure
2. Using the Direct form structure, obtain the cascade form filter structure

7. Consider a signal given by $x(n)=(0.5)^n u(n)$. Decimate the signal by a factor 4 and plotthe output in time domain and frequency domain?

1. Interpolate the signal by a factor of 4 and plot the output in time domain and frequency domain?
2. Compare the spectra and obtain the inference?

Model Question Paper

UNIVERSITY OF KERALA

Fifth Semester B Tech Degree Examination
Branch: Electronics and Communication Engg.

Course: ECT 303 DIGITAL SIGNAL PROCESSING

Time: 3 Hrs Max. Marks: 100

PART A
Answer All Questions. Each question carry 3 marks

1 .Derive the relationship of DFT to Z-transform? (3)K3

2.Find the circular convolution of two sequences $x_1(n)=\{1, 2,-2,1,3\}$,$x_2(n)=\{2,-1,3,1,1\}$ (3)K3

3 Illustrate the basic butterfly computation used in decimation in time radix-2 FFT algorithm? (3) K1

4 Bring out the computational advantage of performing an N-point DFT using radix-2 FFT compared to direct method?

5. Determine the frequency response of a linear phase FIR filter given by the difference equation $y(n)=0.15x(n)+0.25x(n-1)+x(n-3)$. Also find the phase delay (3) K3

6 .An all pole analog filter is given by the transfer function $H(s)=1/(s^2+5s+6)$. Find out the transfer function H(z) of the equivalent digital filter using impulse invariance method. Use T=1s (3) K3

7.Obtain the cascade form realization of the third order IIR filter transfer function given by

$$H(z) = \frac{0.44z^2 + 0.362z + 0.02}{(z^2 + 0.8z + 0.5)(z - 0.4)}$$ (3) K3

8 . Prove that a factor of L up sampler is a linear-time varying system. (3) K3

9. Differentiate between Harvard architecture and Von-Nuemann Architecture used in processors? (3) K1

10. Express the fraction 7/8 and -7/8 in sign-magnitude, two's compliment and one's compliment format? (3) K3

PART B

Answer any one Question from each module. Each question carries 14 Marks

11. a) How will you perform linear convolution using circular convolution? Find the linear convolution of the given sequences x(n) = {2, 9,7, 4} and h(n) = {1, 3, 1, 2} using circular convolution? (8) K3

b) Explain the following properties of DFT a) Linearity b) Complex conjugate property c) Circular Convolution d) Time Reversal (6) K2

OR

12.a.) The first eight points of 14-point DFT of a real valued sequence are
{12, -1+j3, 3+j4, 1-j5, -2+j2, 6+j3, -2-j3, 10}
i) Determine the remaining points
ii) Evaluate x[0] without computing the IDFT of X(k)?

iii) Evaluate IDFT to obtain the real sequence ? (8)K3

b) Explain with appropriate diagrams, the overlap-add method for filtering of long data sequences using DFT? (6) K2

13.a) Compute the 8 point DFT of x(n) = {2,1,-1,3,5,2,4,1} using radix-2 decimation in time FFT algorithm. (9) K3

b)Bring out how a 2N point DFT of a 2N point sequence can be found using the computation of a single N point DFT. (5) K3

OR

14 a.) Find the 8 point DFT of a real sequence x(n)={1,2,2,2,1,0,0,0,0} using radix-2 decimation in frequency algorithm (9)K3

b) Bring out how N-point DFT of two real valued sequences can be found by computing a single N-point DFT. (5) K3

15.a. Design a linear phase FIR low pass filter having length M = 15 and cut-off frequency $\omega_c = \pi/6$. Use Hamming window. (10) K3

b.Prove that if z_1 is a zero of an FIR filter, then $1/z_1$ is also a zero? (4) K2

OR

16. a. Design a digital Butterworth low pass filter with $\omega_p = \pi/6$, $\omega_s = \pi/4$, minimum pass bandgain = -2 dB and minimum stop band attenuation = 8 dB. Use bilinear transformation. (Take T= 1s) (10) K3

b. What is warping effect in bilinear transformation and how it can be eliminated? (4) K2

17.a) Derive and draw the direct form-I, direct form-II and cascade form realization of the given filter, whose difference equation is given as
$y(n)=0.1\,y(n-1)+0.2\,y(n-2)+3\,x(n)+3.6\,x(n-1)+0.6\,x(n-2)$ (9) K3

b) Differentiate between anti-aliasing and anti-imaging filters. (5) K2

OR

18.a)

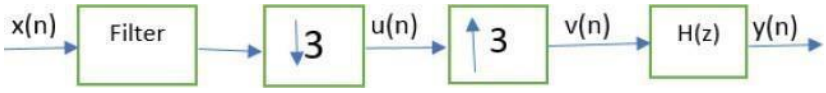

Obtain the expression of output y(n) as a function of x(n) for the multi-rate structure given below? (9) K3

b) Draw the transposed direct form II Structure of the system given by the difference equation y(n)=05.y(n-1)-0.25y(n-2)+x(n)+x(n-1) . (5)K2

19.a.With the help of a functional block diagram, explain the architecture of TMS320C67xx DSP processor? (10) K2

b.What are the prominent features of TMS320C67xx compared to its predecessors ? (4) K2

OR

Explain how to minimize the effect of finite word length in IIR digital filters? (7) K2

b)Explain the roundoff error models used in FFT algorithms? (7) K2

ECT305	ANALOG AND DIGITAL COMMUNICATION	CATEGORY	L	T	P	CREDIT
		PCC	3	1	0	4

Preamble: This course aims to develop analog and digital communication systems.

Prerequisite: ECT 204 Signals and Systems, MAT 204 Probability, Random Process and Numerical Methods

Course Outcomes: After the completion of the course the student will be able to

CO 1	Explain the existent analog communication systems.
CO 2	Apply the concepts of random processes to LTI systems.
CO 3	Apply waveform coding techniques in digital transmission.
CO 4	Apply GS procedure to develop digital receivers.
CO 5	Apply equalizer design to counteract ISI.
CO 6	Apply digital modulation techniques in signal transmission.

Mapping of course outcomes with program outcomes

	PO1	PO2	PO3	PO4	PO5	PO6	PO7	PO8	PO9	PO10	PO11	PO12
CO 1	3	3										
CO 2	3	3	2	3	3							
CO 3	3	3	2	3	3	2						2
CO 4	3	3	2	3	3	2						2
CO 5	3	3	2	3	3	2						2
CO 6	3	3	2	3	3	2						2

"The COs and CO- PO map shall be considered as suggestive only"

Assessment Pattern

Bloom's Category	Continuous Assessment Tests		End Semester Examination
	1	2	
Remember	10	10	20
Understand	30	30	60
Apply	10	10	20
Analyse			
Evaluate			
Create			

Mark distribution

Total Marks	CIE	ESE	ESE Duration
150	50	100	3 hours

Continuous Internal Evaluation Pattern:

Attendance : 10 marks
Continuous Assessment Test (2 numbers) : 25 marks
Assignment/Quiz/Course project : 15 marks

End Semester Examination Pattern: There will be two parts; Part A and Part B. Part A contain 10 questions with 2 questions from each module, having 3 marks for each question. Students should answer all questions. Part B contains 2 questions from each module of which student should answer any one. Each question can have maximum 2 sub-divisions and carry 14 marks.

Course Level Assessment Questions

Course Outcome 1 (CO1): The existent analog communication system

1. What are the needs for analog modulation
2. Give the mathematical model of FM signal and explain its spectrum.

Course Outcome 2 (CO2): Application of random processes

1. Compute the entropy of a Gaussian random variable.
2. A six faced die is thrown by a player. He gets Rs. 100 if face 6 turns up, loses Rs. 20 if face 3 or 4 turn up, gets Rs. 50 if face 5 turns up and loses Rs 10 if face 1 or 2 turn up. Draw the pdf and CDF for the random variable. Check if it is profitable based on statistical expectation.

Course Outcome 3 (CO3): Waveform coding

1. Compute the A and mu law quantized values of a signal that is normalized to 0.8 with A=32 and mu=255.
2. Design a 3-tap linear predictor for speech signals with the autocorrelation vector [0.95,0.85,0.7,0.6] , based on Wiener-Hopf equation. Compute the minimum mean square error.

Course Outcome 4 (CO4): G-S Procedure and effects in the channel

1.

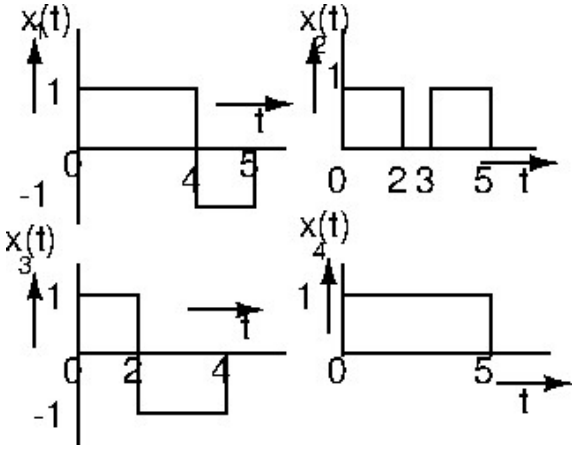

Apply G-S procedure on the following signals and plot their signal space.

2. Derive the Nyquist criterion for zero ISI.

Course Outcome 5 (CO5): Digital modulation

1. Give the mathematical model of a BPSK signal and plot its signal constellation.
2. Draw the BER-SNR plot for the BPSK system

SYLLABUS

Module 1 Analog Communication

Block diagram of a communication system. Need for analog modulation. Amplitude modulation. Equation and spectrum of AM signal. DSB-SC and SSB systems. Block diagram of SSB transmitter and receiver. Frequency and phase modulation. Narrow and wide band FM and their spectra. FM transmitter and receiver.

Module 2 Review of Random Variables and Random Processes

Review of random variables – both discrete and continuous. CDF and PDF, statistical averages. (Only definitions, computations and significance) Entropy, differential entropy. Differential entropy of a Gaussian RV. Conditional entropy, mutual information.

Stochastic processes, Stationarity. Conditions for WSS and SSS. Autocorrelation and power spectral density. LTI systems with WSS as input.

Module 3 Source Coding

Source coding theorems I and II (Statements only). Waveform coding. Sampling and Quantization. Pulse code modulation, Transmitter and receiver. Companding. Practical 15 level A and mu-law companders. DPCM transmitter and receiver. Design of linear predictor. Wiener-Hopf equation. Delta modulation. Slope overload.

Module 4 G-S Procedure and Effects in the Channel

Gram-Schmitt procedure. Signal space.

Baseband transmission through AWGN channel. Mathematical model of ISI. Nyquit criterion for zero ISI. Signal modeling for ISI, Raised cosine and Square-root raised cosine spectrum, Partial response signalling and duobinary coding. Equalization. Design of zero forcing equalizer.

Vector model of AWGN channel. Matched filter and correlation receivers. MAP receiver, Maximum likelihood receiver and probability of error.

Capacity of an AWGN channel (Expression only) -- significance in the design of communication schemes.

Module 5 Digital Modulation Schemes

Digital modulation schemes. Baseband BPSK system and the signal constellation. BPSK

transmitter and receiver. Base band QPSK system and Signal constellations. Plots of BER Vs SNR with analysis. QPSK transmitter and receiver. Quadrature amplitude modulation and signal constellation.

Text Books

1. "Communication Systems", Simon Haykin, Wiley.
2. "Digital Communications: Fundamentals and Applications", Sklar, Pearson.
3. "Digital Telephony", John C. Bellamy, Wiley

References

1. "Principles of Digital Communication," R. Gallager, Oxford University Press
2. "Digital Communication", John G Proakis, Wiley.

Course Contents and Lecture Schedule

No	Topic	No. of Lectures
1	**Analog Communication**	
1.1	Block diagram of communication system, analog and digital systems , need for modulation	2
1.2	Amplitude modulation, model and spectrum and index of modulation	2
1.3	DSB-SC and SSB modulation. SSB transmitter and receiver	2
1.4	Frequency and phase modulation. Model of FM, spectrum of FM signal	2
2	**Review of Random Variables**	
2.1	Review of random variables, CDF and PDF, examples	2
2.2	Entropy of RV, Differential entropy of Gaussian RV, Expectation, conditional expectation, mutual information	4
2.3	Stochastic processes, Stationarity, WSS and SSS. Autocorrelation and power spectral density. Response of LTI systems to WSS	3
3	**Source Coding**	
3.1	Source coding theorems I and II	1
3.2	PCM,Transmitter and receiver, companding Practical A and mu law companders	4
3.3	DPCM, Linear predictor, Wiener Hopf equation	3
3.4	Delta modulator	1

4	**GS Procedure and Channel Effects**	
4.1	G-S procedure	3
4.2	ISI, Nyquist criterion, RS and SRC, PR signalling and duobinary coding	3
4.3	Equalization, design of zero forcing equalizer	3
4.4	Vector model of AWGN channel, Correlation receiver, matched filter	4
4.5	MAP receiver, ML receiver, probability of error	1
4.6	Channel capacity, capacity of Gaussian channel, Its significance in design of digital communication schemes	2
5	**Digital Modulation**	
5.1	Need of digital modulation in modern communication.	1
5.2	Baseband QPSK system, signal constellation. Effect of AWGN, probability of error (with derivation). BER-SNR curve, QPSK transmitter and receiver.	4
5.3	QAM system	1

Model Question Paper

UNIVERSITY OF KERALA

Fifth Semester B Tech Degree Examination

Branch:Electronics and Communication

COURSE: ECT 305 ANALOG AND DIGITAL COMMUNICATION

Time: 3 Hrs **Max. Marks: 100**

PART A

Answer All Questions

1	Explain the need for modulation	(3)*K2*
2	Plot the spectrum of an FM signal	(3)*K2*
3	In a game a six faced die is thrown. If 1 or 2 comes the player gets Rs 30, if 3 or 4 the player gets Rs 10, if 5 comes he loses Rs. 30 and in the event of 6 he loses Rs. 100. Plot the CDF and PDF of gain or loss	(3) *K3*
4	Give the conditions for WSS	(3)*K2*
5	Compute the step size for a delta modulator without slope over-load if the input is $A\cos 2\pi 120t$	(3)*K3*
6	State source coding theorems I and II	(3)*K1*
7	Give the Nyquist criterion for zero ISI.	(3)*K1*
8	Give the mathematical model of ISI	(3)*K2*
9	Plot BER against SNR for a BPSK system	(3)*K2*
10	Draw the signal constellation of a QPSK system with and with-out AWGN.	(3) *K3*

PART B

Answer one question from each module. Each question carries 14 mark.

Module I

11(A)	Give the model of AM signal and plot its spectrum	(10)*K2*
11(B)	If a sinusoidal is amplitude modulated by the carrier $5\cos 2\pi 300t$ to a depth of 30 %, compute the power in the resultant AM signal.	(4)*K3*

OR

12(A)	Explain how SSB is transmitted and received.	(10)*K2*
12(B)	Compute the bandwidth of the narrow band FM signal with modulating signal frequency of $1kHz$ and index of modulation 0.3	*(4) K3*

Module II

13(A)	Compute the entropy of Gaussian random variable.	(10)*K3*
13(B)	Give the relation between autocorrelation and power spectral density of a WSS.	(4)*K2*

OR

14(A)	Test whether the random process $X(t) = A\cos 2\pi ft+\theta$ is WSS if θ is uniformly distributed in the interval $[-\pi,\pi]$	(10)*K3*
14(B)	Explain mutual information. Give its relation with self information.	(4)*K2*

Module III

15(A)	A WSS process with autocorrelation $RX(\tau) = e^{-\alpha\|\tau\|}$ is applied to an LTI system with impulse response $h(t) = e^{-\beta t}$ with $\|\alpha\| > 0$ and $\|\beta\| > 0$. Find the output power spectral density	(10)K3
15(B)	Give the conditions for stationarity in the strict sense.	(4)*K2*

OR

16(A) Find an orthonormal basis set fot the set of signals (7)*K3*

$$s_1(t) = A\sin(2\pi f_0 t); \qquad 0 \le t \le T$$

and

$$s_2(t) = A\cos(2\pi f_0 t); \qquad 0 \le t \le T$$

where $f_0 = \frac{m}{T}$ where m is an integer.

16(B) Plot the above signal constellation and draw the decision region on it. Compute the probability of error. *(7)* *K3*

Module IV

17(A) Compute the probability of error for maximum likely hood detection of binary transmission. *(8)* *K3*

17(B) Explain the term matched filter. Plot the BER-SNR curve for a matched filter receiver (6)*K2*

OR

18(A) Design a zero forcing equalizer for the channel that is characterized by the filter taps *{*1,0.7,0.3*}* (8)*K3*

18(B) Explain partial rsponse signaling (6)*K2*

Module V

19 For a shift keying system defined by $s(t) = A_c\, k\sin(2\pi f_c t) \pm A_c k\cos(2\pi f_c t)$ plot the signal constellation. Compute the probability of error. *(14)* *K3*

OR

20(A) Derive the probability of error for a QPSK system with Gray coding. *(10)* *K3*

20(B) Draw the BER-SNR plot for a QPSK system (4)*K3*

ECT 305 Analog and Digital Communication Simulation Assignments

The following simulation assignments can be done with Python/MATLAB/ SCILAB/LabVIEW The following simulations can be done in MATLAB, Python,R or LabVIEW.

1 A-Law and μ-Law Characteristics

- Create a vector with say 1000 points that spans from −1 to 1.
- Apply A-Law companding on this vector get another vector. Plot it against the first vector for different A values and appreciate the transfer characteristics.
- Repeat the above steps for μ-law as well.

2 Practical A-Law compander

- Implement the 8-bit practical A-law coder and decoder in Appendix B 2 (pp 583–585) in *Digital Telephony by Bellamy*
- Test it with random numbers and speech signals. Observe the 15 levels of quantization.

3 Practical μ-Law compander

- Implement the 8-bit practical μ-law coder and decoder in Appendix B 1 (pp 579–581) in *Digital Telephony by Bellamy*
- Test it with random numbers and speech signals. Observe the 15 levels of quantization.

4 BPSK Transmitter and Receiver

- Cretae a random binary sequence of 5000 bit. Convert it into a bipolar NRZ code.
- Create a BPSK mapper that maps bit 0 to zero phase and bit 1 to π phase.
- Plot the real part of the mapped signal against the imaginary part to observe the signal constellation
- Add AWGN of difference variances to the base band BPSK signal and observe the changes in constellation.
- Realize the BPSK transmitter and receiver in Fig. 6.4 in pager 352 in

Communication Systems by Simon Haykin .

- Add AWGN of different variances and compute the bit error rate (BER) for different SNR values.
- Plot the BER Vs. SNR.
- Plot the theoretical BER-SNR curve, using Eq. 6.19 in pager 351 in *Communication Systems by Simon Haykin* .

5 QPSK Transmitter and Receiver

- Create a random binary sequence of 5000 bit. Convert it into a bipolar NRZ code.
- Create a QPSK mapper that maps bit patterns 00, 10, 11 and 01 to suitable phase values that are odd multiples of $\frac{\pi}{4}$
- Plot the real part of the mapped signal against the imaginary part to observe the signal constellation
- Add AWGN of difference variances to the base band QPSK signal and observe the changes in constellation.
- Realize the QPSK transmitter and receiver in Fig. 6.8 in page 359 in *Communication Systems by Simon Haykin* .
- Add AWGN of different variances and compute the bit error rate (BER) for different SNR values.
- Plot the BER Vs. SNR.
- Plot the theoretical BER-SNR curve, using Eq. 6.33 in page 358 in *Communication Systems by Simon Haykin* .

6 Matched Filter Receiver

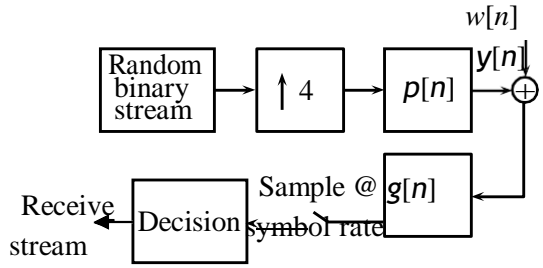

The task is to develop a matched filter receiver, with zero ISI, as shown in the figure below.

- Generate 5000 random bits and up sample the stream by 4.
- For zero ISI, the impulse reponse of the transmitter and receiver filters are the RRC pulse with $\alpha = 0.2$.

$$p(t) = g(t) = (\frac{4\alpha}{\pi\sqrt{T}})[\frac{cos(1+\alpha)\frac{\pi t}{T} + \frac{T}{4\alpha t}sin(1-\alpha)\frac{\pi t}{T}}{1-(\frac{4\alpha t}{T})^2}] \qquad (1)$$

- Plot $p(t)$ and its approximate spectrum and apprecciate.

- Add AWGN ($w[n]$) of different variances and compute the BER-SNR curve for the bit patterns received.

ECT307	CONTROL SYSTEMS	CATEGORY	L	T	P	CREDIT
		PCC	3	1	0	4

Preamble: This course aims to develop the skills for mathematical modeling of various Control systems and stability analysis using time domain and frequency domain approaches.

Prerequisite: EC202 Signals & Systems

CO 1	Analyse electromechanical systems by mathematical modelling and derive their transfer functions
CO 2	Determine Transient and Steady State behaviour of systems using standard test signals
CO 3	Determine absolute stability and relative stability of a system
CO 4	Apply frequency domain techniques to assess the system performance and to design a control system with suitable compensation techniques
CO 5	Analyse system Controllability and Observability using state space representation

Mapping of course outcomes with program outcomes

	PO1	PO2	PO3	PO4	PO5	PO6	PO7	PO8	PO9	PO 10	PO 11	PO 12
CO 1	3	3	2		1							2
CO 2	3	3	2		1							2
CO 3	3	3	3		1							2
CO 4	3	3	3		1							2
CO 5	3	3	3		1							2

"The COs and CO- PO map shall be considered as suggestive only"

Assessment Pattern

Bloom's Category		Continuous Assessment Tests		End Semester Examination
		1	2	
Remember	K1	10	10	10
Understand	K2	20	20	20
Apply	K3	20	20	70
Analyse	K4			
Evaluate				
Create				

Mark distribution

Total Marks	CIE	ESE	ESE Duration
150	50	100	3 hours

Continuous Internal Evaluation Pattern:

Attendance : 10 marks
Continuous Assessment Test (2 numbers) : 25 marks
Assignment/Quiz/Course project : 15 marks

End Semester Examination Pattern: There will be two parts; Part A and Part B. Part A contain 10 questions with 2 questions from each module, having 3 marks for each question. Students should answer all questions. Part B contains 2 questions from each module of which student should answer any one. Each question can have maximum 2 sub-divisions and carry 14 marks.

Course Level Assessment Questions

Course Outcome 1 (CO1): Analyse electromechanical systems by mathematical modelling and derive their transfer functions

1. For the given electrical/ mechanical systems determine transfer function.
2. Using block diagram reduction techniques find the transfer function of the given system.
3. Find the overall gain for the given signal flow graph using Mason's gain equation.

Course Outcome 2 (CO2): Determine Transient and Steady State behaviour of systems using standard test signals

1. Derive an expression for time response of a given first/ second order system to step/ ramp input.
2. Determine step, ramp and parabolic error constants for the given unity feedback control system.
3. Obtain the steady state error of a given system when subjected to an input.

Course Outcome 3 (CO3): Determine absolute stability and relative stability of a system

1. Using Ruth Hurwitz criterion, for the given control system determine the location of roots on S- plane and comment on the stability of the system.
2. Sketch the Root Locus for the given control system.

3. Compare P, PI and PID controllers.

Course Outcome 4 (CO4): Apply frequency domain techniques to assess the system performance and to design a control system with suitable compensation techniques

1. Explain frequency domain specifications.
2. Draw the Nyquist plot for the given control system and determine the range of K for which the system is stable.
3. Plot the bode plot for the given transfer function and find the gain margin and phase margin.
4. Describe the design procedure of a lag/ lead compensator.

Course Outcome 5 (CO5): Analyse system Controllability and Observability using state space representation

1. Obtain the state space representation of the given electrical/ mechanical system.
2. For the given control system, obtain the state equations and output equations:-
3. Plot the bode plot for the given transfer function and find the gain margin and phase margin.
4. Determine the controllability and observability of the given system.

SYLLABUS

Module 1:
Introduction: Basic Components of a Control System, Open-Loop Control Systems and Closed-Loop Control Systems, Examples of control system

Feedback and its effects: Types of Feedback Control Systems, Linear versus Nonlinear Control Systems, Time-Invariant versus Time-Varying Systems.

Mathematical modelling of control systems: Electrical Systems and Mechanical systems.

Transfer Function from Block Diagrams and Signal Flow Graphs: impulse response and its relation with transfer function of linear systems. Block diagram representation and reduction methods, Signal flow graph and Mason's gain formula.

Module 2:
Time Domain Analysis of Control Systems: Introduction- Standard Test signals, Time response specifications.

Time response of first and second order systems to unit step input and ramp inputs, time domain specifications.

Steady state error and static error coefficients.

Frequency domain analysis: Frequency domain specifications, correlation between time and frequency responses.

Module 3:

Stability of linear control systems: Concept of BIBO stability, absolute stability, Routh Hurwitz Criterion, Effect of P, PI & PID controllers.

Root Locus Techniques: Introduction, properties and its construction, Application to system stability studies. Illustration of the effect of addition of a zero and a pole.

Module 4:
Nyquist stability criterion: Fundamentals and analysis

Relative stability: gain margin and phase margin. Stability analysis with Bode plot.

Design of Compensators: Need of compensators, design of lag and lead compensators using Bode plots.

Module 5:
State Variable Analysis of Linear Dynamic Systems: State variables, state equations, state variable representation of electrical and mechanical systems, dynamic equations, merits for higher order differential equations and solution.

Transfer function from State Variable Representation, Solutions of the state equations, state transition matrix

Concept of controllability and observability and techniques to test them - Kalman's Test.

Text Books

1. Farid Golnaraghi, Benjamin C. Kuo, Automatic Control Systems, 9/e, Wiley India.
2. I.J. Nagarath, M.Gopal: Control Systems Engineering (5th-Edition) —New Age International Pub. Co., 2007.
3. Ogata K., Discrete-time Control Systems, 2/e, Pearson Education.

Reference Books

1. I.J. Nagarath, M.Gopal: Scilab Text Companion for Control Systems Engineering (3rd-Edition) —New Age International Pub. Co., 2007.
2. Norman S. Nise, Control System Engineering, 5/e, Wiley India.
3. M. Gopal, Digital Control and State Variable Method, 4/e, McGraw Hill Education India, 2012.
4. Ogata K., Modern Control Engineering, Prentice Hall of India, 4/e, Pearson Education,2002.

5. Richard C Dorf and Robert H. Bishop, Modern Control Systems, 9/e, Pearson Education,2001.

Course Contents and Lecture Schedule

No.	Topic	No. of Lectures
1	**Introduction**	
1.1	Basic Components of a Control System, Open-Loop Control Systems and Closed-Loop Control Systems, Examples of control system	1
1.2	**Feedback and its effects:** Types of Feedback Control Systems, Linear versus Nonlinear Control Systems, Time-Invariant versus Time-Varying Systems	2
1.3	**Mathematical modelling of control systems:** Electrical Systems and Mechanical systems	3
	Transfer Function from Block Diagrams and Signal Flow Graphs	
1.4	Impulse response and its relation with transfer function of linear systems. Block diagram representation and reduction methods	2
	Signal flow graph and Mason's gain formula	2
2	**Time Domain Analysis of Control Systems**	
2.1	Introduction- Standard Test signals, Time response specifications	2
2.2	Time response of first and second order systems to unit step input and ramp inputs, time domain specifications	3
2.3	Steady state error and static error coefficients	2
2.4	**Frequency domain analysis:** Frequency domain specifications, correlation between time and frequency responses.	2
3	**Stability of linear control systems**	
3.1	Stability of linear control systems: concept of BIBO stability, absolute stability, Routh's Hurwitz Criterion	3
3.2	Effect of P, PI & PID controllers	3
	Root Locus Techniques	
3.3	Introduction, properties and its construction, Application to system stability studies. Illustration of the effect of addition of a zero and a pole	3
4	**Nyquist stability criterion**	
4.1	Fundamentals and analysis	2
4.2	**Relative stability:** gain margin and phase margin. Stability analysis with Bode plot	3
4.3	**Design of Compensators:** Need of compensators, design of lag and lead compensators using Bode plots	4

5	**State Variable Analysis of Linear Dynamic Systems**	
5.1	State variables, state equations	3
5.2	State variable representation of electrical and mechanical systems	2
5.3	Dynamic equations, merits for higher order differential equations and solution	2
5.4	Transfer function from State Variable Representation, Solutions of the state equations, state transition matrix	2
5.5	Concept of controllability and observability and techniques to test them - Kalman's Test	4

Simulation Assignments

The following simulations can be done in Python/ Scilab/ Matlab/ LabView:

1. Plot the pole-zero configuration in s-plane for the given transfer function.
2. Determine the transfer function for given closed loop system in block diagram representation.
3. Plot unit step response of given transfer function and find delay time, rise time, peak time and peak overshoot.
4. Determine the time response of the given system subjected to any arbitrary input.
5. Plot root locus of given transfer function, locate closed loop poles for different values of k.
6. Plot bode plot of given transfer function and determine the relative stability by measuring gain and phase margins.
7. Determine the steady state errors of a given transfer function.
8. Plot Nyquist plot for given transfer function and determine the relative stability.
9. Create the state space model of a linear continuous system.
10. Determine the state space representation of the given transfer function.

Model Question paper

UNIVERSITY OF KERALA

FIFTH SEMESTER B. TECH DEGREE EXAMINATION, (**Model Question Paper)**

Course Code: ECT307

Course Name: CONTROL SYSTEMS

Max. Marks: 100 Duration: 3 Hours

PART A

Answer ALL Questions. Each Carries 3 mark.

1 Draw the signal flow graph for the following set of algebraic equations: K2

$x_1=ax_0+bx_1+cx_2$, $x_2=dx_1+ex_3$

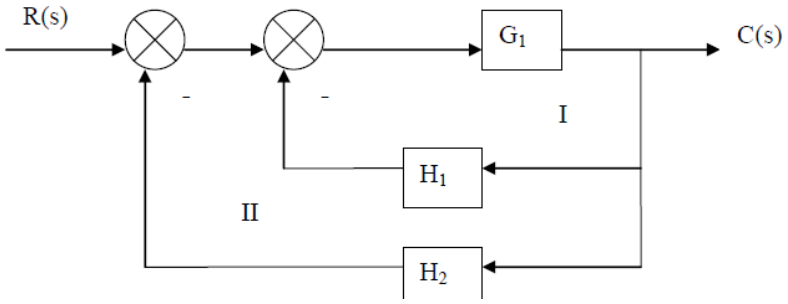

2 Using block diagram reduction techniques find C(s) / R(s) for the given system: K2

3 Derive the expression for peak time of a second order system K2

4 Determine the parabolic error constant for the unity feedback control system G(s) = 10 (S+2)/ (s+1) s^2 K3

5 Using Routh Hurvitz criterion, determine the number of roots in the right half of S-plane for the system $S^4+2S^3+10S^2+20S+5=0$. K3

6 Compare PI, PD and PID controllers. K1

7 State and explain Nyquist Stability criteria. K1

8 Briefly describe the design procedure of a lead compensator. K1

9 A dynamic system is represented by the state equation: K3

$$X=\begin{bmatrix}0 & 1 & 0\\ 0 & 0 & 1\\ 0 & -2 & -3\end{bmatrix} \quad X+\begin{bmatrix}0\\0\\1\end{bmatrix} r$$

Check whether the system is completely controllable.

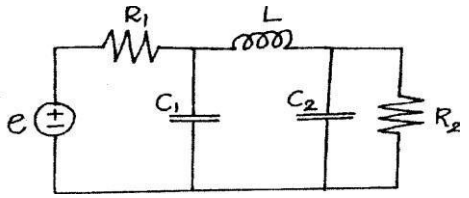

10 Obtain the state space representation of the given electrical system: K3

PART – B

Answer one question from each module; each question carries 14 marks.

Module - I

11a.

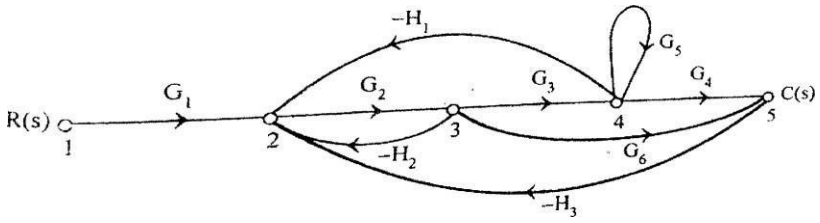

Find the overall gain C(s)/ R(s) for the signal flow graph shown using Mason's gain equation 7 CO1 K3

11b.

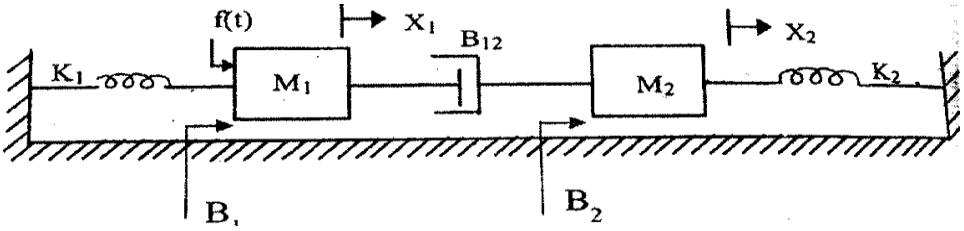

Determine the transfer function $X_1(s)/ F(s)$ for the system shown below: 7 CO1 K3

OR

12a.

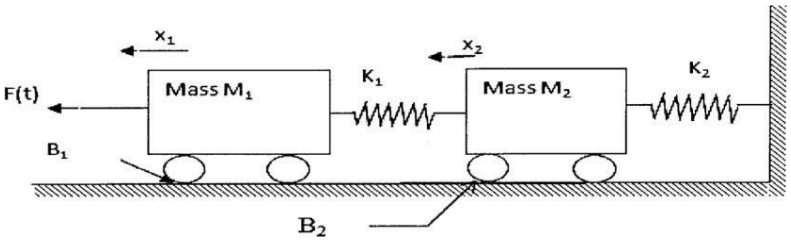

Find the transfer function $X_2(s)/ F(s)$. Also draw the force voltage analogy of the given system: 8 CO1 K3

12b.

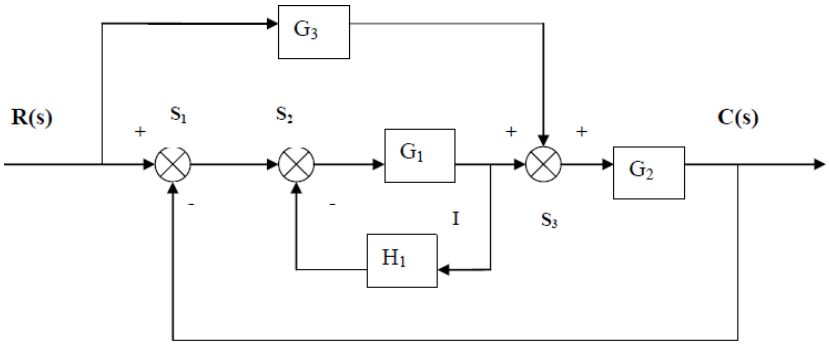

Determine the overall transfer function of the block diagram shown in below figure: 6 CO1 K3

Module - II

13a. The open loop transfer function of a servo system with unity feedback is G(s) = 10/s(0.1s+1). Evaluate the static error constants of the system. Obtain the steady state error of the system when subjected to an input given by $r(t)= a_0+a_1t+a_2t^2/2$ 7 CO2 K2

13b. A unity feedback control system is characterized by an open loop transfer function G(s) = K/ s(s+10). Determine the gain K so that the system will have a damping ratio of 0.5 for this value of K. Determine the settling time, peak overshoot, rise time and peak time for a unit step input. 7 CO2 K2

OR

14a. Find kp, kv, ka and steady state error for a system with open loop transfer function G(s)H(s) = 15 (s+4) (s+9)/ s(s+3) (s+6) (s+8) 7 CO2 K2

14b. Derive the expression for time response of a second order under damped system to step input. 7 CO2 K2

Module - III

15a. Sketch the root locus for G(s)H(s) = K/ s(s+6) (s^2+4s+13) 7 CO3 K3

15b. The characteristic equation of a system is $s^7+9s^6+24s^5+24s^4+24s^3+24s^2+23s+15$. Determine the location of roots on S- plane and hence comment on the stability of the system using Ruth Hurwitz criterion. 7 CO3 K3

OR

16a.	Prove that the breakaway points of the root locus are the solutions of dK/ds = 0.	7
16b.	where K is the open loop gain of the system whose open loop transfer function is G(s).	CO3 K2
17a.	For a system with, F(s) = s4 + 22s3 + 10 s2 + s + K = 0. obtain the marginal value of K, and the frequency of oscillations of that value of K.	7 CO3 K3

Module - IV

17b.	Plot the bode diagram for the transfer function G(S) = 10/ S(1+0.4S) (1+0.1S) and find the gain margin and phase margin.	7 CO4 K3
	The open loop transfer function of a feedback system is given by G(s) = K / s (T1s+1) (T2s+1) Draw the Nyquist plot. Derive an expression for gain K in terms of T1, T2 and specific gain margin Gm.	7 CO4 K3

OR

18a.	A servomechanism has an open loop transfer function of G(s) = 10 / s (1+0.5s) (1+0.1s) Draw the Bode plot and determine the phase and gain margin. A network having the transfer function (1+0.23s)/(1+0.023s) is now introduced in tandem. Determine the new gain and phase margins. Comment upon the improvement in system response caused by the network.	8 CO4 K3
18b.	Draw the Nyquist plot for the system whose open loop transfer function is G(s)H(s) = K/ S(S+2) (S+10). Determine the range of K for which the closed loop system is stable.	6 CO4 K3

Module - V

19a.	Obtain the state model for the given transfer function Y(s)/ U(s) = 1/ (S^2+S+1).	7 CO5 K3
19b.	What is transfer matrix of a control system? Derive the equation for transfer matrix.	7 CO5 K2

OR

20a.	A system is described by the transfer function Y(s)/ U(s) = 10 (s+4)/ s (s+2) (s+3). Find state and output equations of the system.	7 CO5 K3
20b.	Determine the state transition matrix of $A=\begin{bmatrix} 2 & 0 \\ -1 & 2 \end{bmatrix}$	7 CO5 K3

HUT 300	Industrial Economics & Foreign Trade	Category	L	T	P	CREDIT
		HSMC	3	0	0	3

Preamble: To equip the students to take industrial decisions and to create awareness of economicenvironment.

Prerequisite: Nil

Course Outcomes: After the completion of the course the student will be able to

CO1	Explain the problem of scarcity of resources and consumer behaviour, and to evaluate the impact of government policies on the general economic welfare. (Cognitive knowledge level: **Understand**)
CO2	Take appropriate decisions regarding volume of output and to evaluate the social cost of production. (Cognitive knowledge level: **Apply**)
CO3	Determine the functional requirement of a firm under various competitive conditions. (Cognitive knowledge level: **Analyse**)
CO4	Examine the overall performance of the economy, and the regulation of economic fluctuations and its impact on various sections in the society. (Cognitive knowledge level: **Analyse**)
CO5	Determine the impact of changes in global economic policies on the business opportunities of a firm. (Cognitive knowledge level: **Analyse**)

Mapping of course outcomes with program outcomes

	PO1	PO2	PO3	PO4	PO5	PO6	PO7	PO8	PO9	PO10	PO11	PO12
CO1	2										3	
CO2	2	2			2	2	3				3	
CO3	2	2	1								3	
CO4	2	2	1			1					3	
CO5	2	2	1								3	

"The COs and CO- PO map shall be considered as suggestive only"

Abstract POs defined by National Board of Accreditation			
PO#	**Broad PO**	**PO#**	**Broad PO**
PO1	Engineering Knowledge	PO7	Environment and Sustainability
PO2	Problem Analysis	PO8	Ethics
PO3	Design/Development of solutions	PO9	Individual and team work
PO4	Conduct investigations of complex problems	PO10	Communication
PO5	Modern tool usage	PO11	Project Management and Finance
PO6	The Engineer and Society	PO12	Lifelong learning

Assessment Pattern

Bloom's Category	Continuous Assessment Tests		End Semester Examination Marks
	Test 1 (Marks)	Test 2 (Marks)	
Remember	**15**	**15**	**30**
Understand	**20**	**20**	**40**
Apply	**15**	**15**	**30**

Mark Distribution

Total Marks	CIE Marks	ESE Marks	ESE Duration
150	**50**	**100**	**3 hours**

Continuous Internal Evaluation Pattern:

Attendance : 10 marks

Continuous Assessment - Test (2 numbers) : 25 marks

Continuous Assessment - Assignment : 15 marks

Internal Examination Pattern:

Each of the two internal examinations has to be conducted out of 50 marks. First series test shall be preferably conducted after completing the first half of the syllabus and the second series test shall be preferably conducted after completing remaining part of the syllabus. There will be two parts: Part A and Part B. Part A contains 5 questions (preferably, 2 questions each from the completed modules and 1 question from the partly completed module), having 3 marks for each question adding up to 15 marks for part A. Students should answer all questions from Part A. Part B contains 7 questions (preferably, 3 questions each from the completed modules and 1 question from the partly completed module), each with 7 marks. Out of the 7 questions, a studentshould answer any 5.

End Semester Examination Pattern:

There will be two parts; Part A and Part B

Part A : 30 marks

Part B : 70 marks

Part A contains 10 questions with 2 questions from each module, having 3 marks for each question. Students should answer all questions. Part B contains 2 questions from each module of which a student should answer any one. Each question can have maximum 3 sub-divisions and carries 14 marks.

SYLLABUS

HUT 300 Industrial Economics & Foreign Trade

Module 1 (Basic Concepts and Demand and Supply Analysis)

Scarcity and choice - Basic economic problems- PPC – Firms and its objectives – types of firms – Utility – Law of diminishing marginal utility – Demand and its determinants – law of demand – elasticity of demand – measurement of elasticity and its applications – Supply, law of supply and determinants of supply – Equilibrium – Changes in demand and supply and its effects – Consumer surplus and producer surplus (Concepts) – Taxation and deadweight loss.

Module 2 (Production and cost)

Production function – law of variable proportion – economies of scale – internal and external economies – Isoquants, isocost line and producer's equilibrium – Expansion path – Technical progress and its implications – Cobb-Douglas production function - Cost concepts – Social cost: private cost and external cost – Explicit and implicit cost – sunk cost - Short run cost curves - long run cost curves – Revenue (concepts) – Shutdown point – Break-even point.

Module 3 (Market Structure)

Perfect and imperfect competition – monopoly, regulation of monopoly, monopolistic completion(features and equilibrium of a firm) – oligopoly – Kinked demand curve – Collusive oligopoly (meaning) – Non-price competition – Product pricing – Cost plus pricing – Target return pricing – Penetration pricing – Predatory pricing – Going rate pricing – Price skimming.

Module 4 (Macroeconomic concepts)

Circular flow of economic activities – Stock and flow – Final goods and intermediate goods - Gross Domestic Product - National Income – Three sectors of an economy- Methods of measuring national income – Inflation- causes and effects – Measures to control inflation- Monetary and fiscal policies – Business financing- Bonds and shares -Money market and Capitalmarket – Stock market – Demat account and Trading account - SENSEX and NIFTY.

Module 5 (International Trade)

Advantages and disadvantages of international trade - Absolute and Comparative advantage theory Heckscher - Ohlin theory - Balance of payments – Components – Balance of Payments deficit and devaluation – Trade policy – Free trade versus protection – Tariff and non-tariffbarriers.

Reference Materials

1. Gregory N Mankiw, 'Principles of Micro Economics', Cengage Publications
2. Gregory N Mankiw, 'Principles of Macro Economics', Cengage Publications
3. Dwivedi D N, 'Macro Economics', Tata McGraw Hill, New Delhi.
4. Mithani D M, 'Managerial Economics', Himalaya Publishing House, Mumbai.
5. Francis Cherunilam, 'International Economics', McGraw Hill, New Delhi.

Sample Course Level Assessment Questions

Course Outcome 1 (CO1):

1. Why does the problem of choice arise?
2. What are the central problems?
3. How do we solve the basic economic problems?
4. What is the relation between price and demand?
5. Explain deadweight loss due to the imposition of a tax.

Course Outcome 2 (CO2):

1. What is shutdown point?
2. What do you mean by producer equilibrium?
3. Explain break-even point;
4. Suppose a chemical factory is functioning in a residential area. What are the external costs?

Course Outcome 3 (CO3):

1. Explain the equilibrium of a firm under monopolistic competition.
2. Why is a monopolist called price maker?
3. What are the methods of non-price competition under oligopoly?

4 .What is collusive oligopoly?

Course Outcome 4 (CO4):

1. What is the significance of national income estimation?
2. How is GDP estimated?
3. What are the measures to control inflation?
4. How does inflation affect fixed income group and wage earners?

Course Outcome 5 (CO5):

1. What is devaluation?
2. Suppose a foreign country imposes a tariff on Indian goods. How does it affect India's exports?
3. What is free trade?
4. What are the arguments in favour of protection?

Model Question paper

QP CODE: **PAGES:3**

Reg No:_____ **Name :_____**

UNIVERSITY OF KERALA

FIFTH /SIXTH SEMESTERB.TECH DEGREE EXAMINATION, MONTH & YEAR

Course Code: HUT 300

Course Name: Industrial Economics & Foreign Trade

Max.Marks:100 **Duration: 3 Hours**

PART A

Answer all Questions. Each question carries 3 Marks

1. Why does an economic problem arise?

2. What should be the percentage change in price of a product if the sale is to be increased by 50 percent and its price elasticity of demand is 2?

3. In the production function $Q= 2 L^{1/2}K^{1/2,}$ if L= 36, how many units of capital are required to produce 60 units of output

4. Suppose in the short run AVC<P<AC. Will this firm produceor shut down? Give reason.

5. What is predatory pricing?

6. What do you mean by non- price competition under oligopoly?

7. What are the important economic activities under primary sector?

8. Distinguish between a bond and share?

9. What are the major components of balance of payments?

10. What is devaluation?

(10 x 3 = 30 marks)

PART B

(Answer one full question from each module, each question carries 14 marks)

MODULE I

11. a) Prepare a utility schedule showing units of consumption, total utility and marginal utility, and explain the law of diminishing marginal utility. Point out any three limitations of the law.

b) How is elasticity of demand measured according to the percentage method? How is the measurement of elasticity of demand useful for the government?

Or

12. a) Explain the concepts consumer surplus and producer surplus.

- Suppose the government imposes a tax on a commodity where the tax burden met by the consumers. Draw a diagram and explain dead weight loss. Mark consumer surplus, producer surplus, tax revenue and dead weight loss in the diagram.

MODULE II

13. a) What are the advantages of large-scale production?

- Explain Producer equilibrium with the help of isoquants and isocost line. What is expansion path?

Or

14. a) Explain break-even analysis with the help of a diagram.

- Suppose the monthly fixed cost of a firm is Rs. 40000 and its monthly total variable cost is Rs. 60000.
    - If the monthlysales is Rs. 120000 estimate contribution and break-even sales.
    - If the firm wants to get a monthly profit of Rs.40000, what should be the sales?

- The total cost function of a firm is given as $TC=100+50Q - 11Q^2+Q^3$. Find marginal cost when output equals 5 units.

MODULE III

15. a) What are the features of monopolistic competition?

b) Explain the equilibrium of a firm earning supernormal profit under monopolistic competition.

Or

16.a) Make comparison between perfect competition and monopoly.

b) Explain price rigidity under oligopoly with the help of a kinked demand curve.

MODULE IV

1. a) How is national income estimated under product method and expenditure method?

b) Estimate GDPmp, GNPmp and National income

Private consumption expenditure	= 2000 (in 000 cores)
Government Consumption	= 500
NFIA	= -(300)
Investment	= 800
Net=exports	=700
Depreciation	= 400
Net-indirect tax	= 300

Or

18. a) What are the monetary and fiscal policy measures to control inflation?

b) What is SENSEX?

MODULE V

19. a) What are the advantages of disadvantages of foreign trade?

b) Explain the comparative cost advantage.

Or

20. a) What are the arguments in favour protection?

b) Examine the tariff and non-tariff barriers to international trade.

(5 × 14 = 70 marks)

Teaching Plan

Module 1 (Basic concepts and Demand and Supply Analysis)		**7 Hours**
1.1	Scarcity and choice – Basic economic problems - PPC	1 Hour
1.2	Firms and its objectives – types of firms	1 Hour
1.3	Utility – Law of diminishing marginal utility – Demand – law of demand	1 Hour
1.4	Measurement of elasticity and its applications	1 Hour
1.5	Supply, law of supply and determinants of supply	1 Hour
1.6	Equilibrium – changes in demand and supply and its effects	1 Hour
1.7	Consumer surplus and producer surplus (Concepts) – Taxation and deadweight loss.	1 Hour
Module 2 (Production and cost)		**7 Hours**
2.1	Productions function – law of variable proportion	1 Hour
2.2	Economies of scale – internal and external economies	1 Hour
2.3	producers equilibrium – Expansion path	1 Hour
2.4	Technical progress and its implications – cob Douglas Production function	1 Hour
2.5	Cost concepts – social cost: private cost and external cost – Explicit and implicit cost – sunk cost	1 Hour
2.6	Short run cost curves & Long run cost curves	1 Hour
2.7	Revenue (concepts) – shutdown point – Break-even point.	1 Hour

Module 3 (Market Structure)		6 hours
3.1	Equilibrium of a firm, MC – MR approach and TC – TR approach	1 Hour
3.2	Perfect competition & Imperfect competition	1 Hour
3.3	Monopoly – Regulation of monopoly – Monopolistic competition	1 Hour
3.4	Oligopoly – kinked demand curve	1 Hour
3.5	Collusive oligopoly (meaning) – Non price competition	1 Hour
3.6	Cost plus pricing – Target return pricing – Penetration, Predatory pricing – Going rate pricing – price skimming	1 Hour

Module 4 (Macroeconomic concepts)		7 Hours
4.1	Circular flow of economic activities	1 Hour
4.2	Stock and flow – Final goods and intermediate goods – Gross Domestic Product - National income – Three sectors of an economy	1 Hour
4.3	Methods of measuring national income	1 Hour
4.4	Inflation – Demand pull and cost push – Causes and effects	1 Hour
4.5	Measures to control inflation – Monetary and fiscal policies	1 Hour
4.6	Business financing – Bonds and shares – Money market and capital market	1 Hour
4.7	Stock market – Demat account and Trading account – SENSEX and NIFTY	1 Hour
Module 5 (International Trade)		**8 Hours**
5.1	Advantages and disadvantages of international trade	1 Hour
5.2	Absolute and comparative advantage theory	2 Hour
5.3	Heckscher – Ohlin theory	1 Hour
5.4	Balance of payments - components	1 Hour
5.5	Balance of payments deficit and devaluation	1 Hour
5.6	Trade policy – Free trade versus protection	1 Hour
5.7	Tariff and non tariff barriers.	1 Hour

HUT310	Management for Engineers	Category	L	T	P	Credit
		HMC	3	0	0	3

P

reamble: This course is intended to help the students to learn the basic concepts and functions of management and its role in the performance of an organization and to understand various decision-making approaches available for managers to achieve excellence. Learners shall have a broad view of different functional areas of management like operations, human resource, financeand marketing.

Prerequisite: Nil

Course Outcomes After the completion of the course the student will be able to

CO1	Explain the characteristics of management in the contemporary context (Cognitive Knowledge level: **Understand**).
CO2	Describe the functions of management (Cognitive Knowledge level: **Understand**).
CO3	Demonstrate ability in decision making process and productivity analysis (Cognitive Knowledge level: **Understand**).
CO4	Illustrate project management technique and develop a project schedule (Cognitive Knowledge level: **Apply**).
CO5	Summarize the functional areas of management (Cognitive Knowledge level: **Understand**).
CO6	Comprehend the concept of entrepreneurship and create business plans (Cognitive Knowledge level: **Understand**).

Mapping of course outcomes with program outcomes

	PO1	PO2	PO3	PO4	PO5	PO6	PO7	PO8	PO9	PO10	PO11	PO12
CO1	2				1	2	2	2		2	1	1
CO2	2				1	1		2	1	2	1	1
CO3	2	2	2	2	1							
CO4	2	2	2	2	1						2	1
CO5	2					1	1		1	2	1	
CO6		2	2	2	1	1	1	1	1	1	1	1

"The COs and CO- PO map shall be considered as suggestive only"

Abstract POs defined by National Board of Accreditation			
PO1	Engineering Knowledge	PO7	Environment and Sustainability
PO2	Problem Analysis	PO8	Ethics
PO3	Design/Development of solutions	PO9	Individual and team work
PO4	Conduct investigations of complex problems	PO10	Communication
PO5	Modern tool usage	PO11	Project Management and Finance
PO6	The Engineer and Society	PO12	Lifelong learning

Assessment Pattern

Bloom's Category	Test 1 (Marks in percentage)	Test 2 (Marks in percentage)	End Semester Examination (Marks in percentage)
Remember	15	15	30
Understand	15	15	30
Apply	20	20	40
Analyse			
Evaluate			
Create			

Mark Distribution

Total Marks	CIE Marks	ESE Marks	ESE Duration
150	**50**	**100**	**3 Hours**

Continuous Internal Evaluation Pattern:

Attendance : 10 marks

Continuous Assessment – Test : 25 marks

Continuous Assessment - Assignment : 15 marks

Internal Examination Pattern:

Each of the two internal examinations has to be conducted out of 50 marks. First series test shall be preferably conducted after completing the first half of the syllabus and the second series test shall be preferably conducted after completing remaining part of the syllabus. There will be two parts: Part A and Part B. Part A contains 5 questions (preferably, 2 questions each from the completed modules and 1 question from the partly completed module), having 3 marks for each question adding up to 15 marks for part A. Students should answer all questions from Part A.Part B contains 7 questions (preferably, 3 questions each from the completed modules and 1 question from the partly completed module), each with 7 marks. Out of the 7 questions, a studentshould answer any 5.

End Semester Examination Pattern:

There will be two parts; Part A and Part B. Part A contains 10 questions with 2 questions from each module, having 3 marks for each question. Students should answer all questions. Part B contains 2 questions from each module of which a student should answer any one. Each questioncan have maximum 2 sub-divisions and carries 14 marks.

SYLLABUS

HUT 310 Management for Engineers (35 hrs)

Module 1 (Introduction to management Theory- 7 Hours)

Introduction to management theory, Management Defined, Characteristic of Management, Management as an art-profession, System approaches to Management, Task and Responsibilities of a professional Manager, Levels of Manager and Skill required.

Module 2 (management and organization- 5 hours)

Management Process, Planning types , Mission, Goals, Strategy, Programmes, Procedures, Organising, Principles of Organisation, Delegation, Span of Control, Organisation Structures, Directing, Leadership, Motivation, Controlling..

Module 3 (productivity and decision making- 7 hours)

Concept of productivity and its measurement; Competitiveness; Decision making process; decision making under certainty, risk and uncertainty; Decision trees; Models of decision making.

Module 4 (project management- 8 hours)

Project Management, Network construction, Arrow diagram, Redundancy. CPM and PERT Networks, Scheduling computations, PERT time estimates, Probability of completion of project, Introduction to crashing.

Module 5 (functional areas of management- 8 hours)

Introduction to functional areas of management, Operations management, Human resourcesmanagement, Marketing management, Financial management, Entrepreneurship, Business plans, Corporate social responsibility, Patents and Intellectual property rights.

References:

1. H. Koontz, and H. Weihrich, Essentials of Management: An International Perspective. 8th ed., McGraw-Hill, 2009.

2. P C Tripathi and P N Reddy, Principles of management, TMH, 4th edition, 2008.

3. P. Kotler, K. L. Keller, A. Koshy, and M. Jha, Marketing Management: A South Asian Perspective. 14th ed., Pearson, 2012.

4. M. Y. Khan, and P. K. Jain, Financial Management, Tata-McGraw Hill, 2008.

5. R. D. Hisrich, and M. P. Peters, Entrepreneurship: Strategy, Developing, and Managing a New Enterprise, 4th ed., McGraw-Hill Education, 1997.

6. D. J. Sumanth, Productivity Engineering and Management, McGraw-Hill Education, 1985.

7. K.Ashwathappa, 'Human Resources and Personnel Management', TMH, 3 rd edition, 2005.

8. R. B. Chase, Ravi Shankar and F. R. Jacobs, Operations and Supply Chain Management, 14th ed. McGraw Hill Education (India), 2015.

Sample Course Level Assessment Questions

Course Outcome1 (CO1): Explain the systems approach to management?

Course Outcome 2 (CO2): Explain the following terms with a suitable example Goal, Objective, and Strategy.

Course Outcome 3 (CO3): Mr. Shyam is the author of what promises to be a successful novel. He has the option to either publish the novel himself or through a publisher. The publisher is offering Mr. Shyam Rs. 20,000 for signing the contract. If the novel is successful, it will sell 200,000 copies. Else, it will sell 10,000 copies only. The publisher pays a Re. 1 royalty per copy. A market survey indicates that there is a 70% chance that the novel will be successful. If Mr. Shyam undertakes publishing, he will incur an initial cost of Rs. 90,000 for printing and marketing., but each copy sold will net him Rs. 2. Based on the given information and the decision analysis method, determine whether Mr. Shyam should accept the publisher's offer orpublish the novel himself.

Course Outcome 4 (CO4): Explain the concepts of crashing and dummy activity in project management.

Course Outcome 5 (CO5): Derive the expression for the Economic order quantity (EOQ)?

Course Outcome 6 (CO6): Briefly explain the theories of Entrepreneurial motivation.?

Model Question Paper

QP CODE: PAGES: 4

Reg No:_____ Name:_____

UNIVERSITY OF KERALA

FIFTH SEMESTER B.TECH DEGREE EXAMINATION, MONTH & YEAR

Course Code: HUT 310

Course name: Management for Engineers

Max Marks: 100 Duration: 3 Hours

PART-A (Answer All Questions. Each question carries 3 marks)

1. "Management is getting things done through other." Elaborate.

2. Comment on the true nature of management. Is it a science or an art?

3. Planning is looking ahead and controlling is looking back. Comment with suitable examples

4. Explain the process of communication?

5. Explain the hierarchy of objectives?

6. Explain the types of decisions?

7. Describe the Economic man model?

8. Explain the concepts of crashing and dummy activity in project management.

9. Differentiate the quantitative and qualitative methods in forecasting.

10. What are the key metrics for sustainability measurement? What makes the measurement and reporting of sustainability challenging?

PART-B (Answer any one question from each module)

11. a) Explain the systems approach to management. **(10)**

b) Describe the roles of a manager **(4)**

OR

12. a) Explain the 14 principles of administrative management? **(10)**

b) Explain the different managerial skills **(4)**

13. a) What are planning premises, explain the classification of planning premises. **(10)**

b) Distinguish between strategy and policy. How can policies be made effective. **(4)**

OR

14 a) Explain three motivational theories. **(9)**

b) Describe the managerial grid. **(5)**

15. a) Modern forest management uses controlled fires to reduce fire hazards and to stimulate new forest growth. Management has the option to postpone or plan a burning. In a specific forest tract, if burning is postponed, a general administrative cost of Rs. 300 is incurred. If a controlled burning is planned, there is a 50% chance that good weather will prevail and burning will cost Rs. 3200. The results of the burning may be either successful with probability 0.6 or marginal with probability 0.4. Successful execution will result in an estimated benefit of Rs. 6000, and marginal execution will provide only Rs. 3000 in benefits. If the weather is poor, burning will be cancelled incurring a cost of Rs. 1200 and no benefit. i) Develop a decision tree for the problem.

(ii) Analyse the decision tree and determine the optimal course of action. **(8)**

b) Student tuition at ABC University is $100 per semester credit hour. The Education department supplements the university revenue by matching student tuition, dollars per dollars. Averageclass size for typical three credit course is 50 students. Labour costs are $4000 per class, materialcosts are $20 per student, and overhead cost are $25,000 per class. (a) Determine the total factor productivity. (b) If instructors deliver lecture 14 hours per week and the semester lasts for 16 weeks, what is the labour productivity? **(6)**

OR

16. a) An ice-cream retailer buys ice cream at a cost of Rs. 13 per cup and sells it for Rs. 20 per cup; any remaining unsold at the end of the day, can be disposed at a salvage price of Rs. 2.5 per cup. Past sales have ranged between 13 and 17 cups per day; there is no reason to believe that sales volume will take on any other magnitude in future. Find the expected monetary value andE O L , i f t h e s a l e s h i s t o r y h a s t h e f o l l o w i n g p r o b a b i l i t i e s : **(9)**

Market Size	13	14	15	16	17
Probability	0.10	0.15	0.15	0.25	0.35

b) At Modem Lumber Company, Kishore the president and a producer of an apple crates sold to growers, has been able, with his current equipment, to produce 240 crates per 100 logs. He currently purchases 100 logs per day, and each log required 3 labour hours to process. He believes that he can hire a professional buyer who can buy a better quality log at the same cost. Ifthis is the case, he increases his production to 260 crates per 100 logs. His labour hours will increase by 8 hours per day. What will be the impact on productivity (measured in crates per labour-hour) if the buyer is hired? What is the growth in productivity in this case?**(5)**

17. a) A project has the following list of activities and time estimates:

Activity	**Time (Days)**	**Immediate Predecessors**
A	1	-
B	4	A
C	3	A
D	7	A
E	6	B
F	2	C, D
G	7	E, F
H	9	D
I	4	G, H

Draw the network. (b) Show the early start and early finish times. (c) Show the critical path.

b) An opinion survey involves designing and printing questionnaires, hiring and training personnel, selecting participants, mailing questionnaires and analyzing data. Develop the precedence relationships and construct the project network. **(4)**

OR

18. a) The following table shows the precedence requirements, normal and crash times, and normal and crash costs for a construction project:

Activity	Immediate Predecessors	Required Time (Weeks)		Cost (Rs.)	
		Normal	Crash	Normal	Crash
A	-	4	2	10,000	11,000
B	A	3	2	6,000	9,000
C	A	2	1	4,000	6,000
D	B	5	3	14,000	18,000
E	B, C	1	1	9,000	9,000
F	C	3	2	7,000	8,000
G	E, F	4	2	13,000	25,000
H	D, E	4	1	11,000	18,000
I	H, G	6	5	20,000	29,000

Draw the network. (b) Determine the critical path. (c) Determine the optimal duration and the associated cost. **(10)**

b) Differentiate between CPM and PERT. **(4)**

19. a) What is meant by market segmentation and explain the process of market segmentation **(8)**

b) The Honda Co. in India has a division that manufactures two-wheel motorcycles. Its budgetedsales for Model G in 2019 are 80,00,000 units. Honda's target ending inventory is 10,00, 000 units and its beginning inventory is 12, 00, 000 units. The company's budgeted selling price to its distributors and dealers is Rs. 40, 000 per motorcycle. Honda procures all its wheels from an

outside supplier. No defective wheels are accepted. Honda's needs for extra wheels for replacement parts are ordered by a separate division of the company. The company's target ending inventory is 3,00,000 wheels and its beginning inventory is 2,00,000 wheels. The budgeted purchase price is Rs. 1,600 per wheel.

(a) Compute the budgeted revenue in rupees.

(b) Compute the number of motorcycles to be produced.

Compute the budgeted purchases of wheels in units and in rupees? **(6)**

OR

20. a) a) "Human Resource Management policies and principles contribute to effectiveness, continuity and stability of the organization". Discuss. (b) What is a budget? Explain how sales budget and production budgets are prepared? **(10)**

b) Distinguish between the following: (a) Assets and Liabilities (b) Production concept and Marketing concept (c) Needs and Wants (d) Design functions and Operational control functions in operations **(4)**

Teaching Plan

Sl.No	TOPIC	SESSION
	Module I	
1.1	Introduction to management	1
1.2	Levels of managers and skill required	2
1.3	Classical management theories	3
1.4	neo-classical management theories	4
1.5	modern management theories	5
1.6	System approaches to Management,	6
1.7	Task and Responsibilities of a professional Manager	7
	Module 2	
2.1	Management process – planning	8
2.2	Mission – objectives – goals – strategy – policies – programmes – procedures	9
2.3	Organizing, principles of organizing, organization structures	10
2.4	Directing, Leadership	11
2.5	Motivation, Controlling	12
	Module III	
3.1	Concept of productivity and its measurement Competitiveness	13
3.2	Decision making process;	14
3.3	Models in decision making	15
3.4	Decision making under certainty and risk	16
3.5	Decision making under uncertainty	17
3.6	Decision trees	18
3.7	Models of decision making.	19
	Module IV	
4.1	Project Management	20

Sl.No	TOPIC	SESSION
	Module I	
4.2	Network construction	21
4.3	Arrow diagram, Redundancy	22
4.4	CPM and PERT Networks	23
4.5	Scheduling computations	24
4.6	PERT time estimates	25
4.7	Probability of completion of project	26
4.8	Introduction to crashing	
	Module V	
5.1	Introduction to functional areas of management,	28
5.2	Operations management	29
5.3	Human resources management ,	30
5.4	Marketing management	31
5.5	Financial management	32
5.6	Entrepreneurship,	33
5.7	Business plans	34
5.8	Corporate social responsibility, Patents and Intellectual property rights	35

MCN 301	DISASTER MANAGEMENT	Category	L	T	P	CREDIT	YEAR OF INTRODUCTION
		Non - Credit	2	0	0	Nil	2019

Preamble: The objective of this course is to introduce the fundamental concepts of hazards anddisaster management.

Prerequisite: Nil

Course Outcomes: After the completion of the course the student will be able to

CO1	Define and use various terminologies in use in disaster management parlance and organise each of these terms in relation to the disaster management cycle (Cognitive knowledge level: **Understand**).
CO2	Distinguish between different hazard types and vulnerability types and do vulnerability assessment (Cognitive knowledge level: **Understand**).
CO3	Identify the components and describe the process of risk assessment, and apply appropriate methodologies to assess risk (Cognitive knowledge level: **Understand**).
CO4	Explain the core elements and phases of Disaster Risk Management and develop possible measures to reduce disaster risks across sector and community (Cognitive knowledge level: **Apply**)
CO5	Identify factors that determine the nature of disaster response and discuss the various disaster response actions (Cognitive knowledge level: **Understand**).
CO6	Explain the various legislations and best practices for disaster management and risk reduction at national and international level (Cognitive knowledge level: **Understand**).

Mapping of course outcomes with program outcomes

	PO1	PO2	PO3	PO4	PO5	PO6	PO7	PO8	PO 9	PO1 0	PO1 1	PO1 2
CO1		2				2				2		2
CO2	2	3	2		2	2	3			3		2
CO3	2	3	2	2	2	2	3			3		2
CO4	3	3	3		2	2	3					2
CO5	3	3			2	2	3					2
CO6	3					2	3	3				2

"The COs and CO- PO map shall be considered as suggestive only"

Abstract POs defined by National Board of Accreditation			
PO#	Broad PO	PO#	Broad PO
PO1	Engineering Knowledge	PO7	Environment and Sustainability
PO2	Problem Analysis	PO8	Ethics
PO3	Design/Development of solutions	PO9	Individual and team work
PO4	Conduct investigations of complex problems	PO10	Communication
PO5	Modern tool usage	PO11	Project Management and Finance
PO6	The Engineer and Society	PO12	Life long learning

Assessment Pattern

Bloom's Category	Continuous Assessment Tests		End Semester Examination Marks
	Test 1 (Marks)	Test 2 (Marks)	
Remember	10	10	20
Understand	25	25	50
Apply	15	15	30
Analyze			
Evaluate			
Create			

Mark Distribution

Total Marks	CIE Marks	ESE Marks	ESE Duration
150	50	100	3 hours

Continuous Internal Evaluation Pattern:

Attendance : 10 marks

Continuous Assessment - Test : 25 marks

Continuous Assessment - Assignment : 15 marks

Internal Examination Pattern:

Each of the two internal examinations has to be conducted out of 50 marks. First series test shall be preferably conducted after completing the first half of the syllabus and the second series test shall be preferably conducted after completing remaining part of the syllabus. There will be two parts: Part A and Part B. Part A contains 5 questions (preferably, 2 questions each from the completed modules and 1 question from the partly completed module), having 3 marks for each question adding up to 15 marks for part A. Students should answer all questions from Part A.

Part B contains 7 questions (preferably, 3 questions each from the completed modules and 1 question from the partly completed module), each with 7 marks. Out of the 7 questions, a studentshould answer any 5.

End Semester Examination Pattern:

There will be two parts; Part A and Part B. Part A contain 10 questions with 2 questions from each module, having 3 marks for each question. Students should answer all questions. Part B contains 2 questions from each module of which a student should answer any one. Each questioncan have maximum 2 sub-divisions and carries 14 marks

SYLLABUS

MCN 301 Disaster Management

Module 1

Systems of earth

Lithosphere- composition, rocks, soils; Atmosphere-layers, ozone layer, greenhouse effect, weather, cyclones, atmospheric circulations, Indian Monsoon; hydrosphere- Oceans, inland waterbodies; biosphere

Definition and meaning of key terms in Disaster Risk Reduction and Management- disaster, hazard, exposure, vulnerability, risk, risk assessment, risk mapping, capacity, resilience, disaster risk reduction, disaster risk management, early warning systems, disaster preparedness, disaster prevention, disaster mitigation, disaster response, damage assessment, crisis counseling, needs assessment.

Module 2

Hazard types and hazard mapping; Vulnerability types and their assessment- physical, social, economic and environmental vulnerability.

Disaster risk assessment –approaches, procedures.

Module 3

Disaster risk management -Core elements and phases of Disaster Risk Management

Measures for Disaster Risk Reduction – prevention, mitigation, and preparedness. Disaster

response- objectives, requirements; response planning; types of responses. Relief;

international relief organizations.

Module 4

Participatory stakeholder engagement; Disaster communication- importance, methods, barriers; Crisis counseling

Capacity Building: Concept – Structural and Non-structural Measures, Capacity Assessment; Strengthening Capacity for Reducing Risk

Module 5

Common disaster types in India; Legislations in India on disaster management; National disaster management policy; Institutional arrangements for disaster management in India.

The Sendai Framework for Disaster Risk Reduction- targets, priorities for action, guidingprinciples

Reference Text Book

1. R. Subramanian, Disaster Management, Vikas Publishing House, 2018

2. M. M. Sulphey, Disaster Management, PHI Learning, 2016

3. UNDP, Disaster Risk Management Training Manual, 2016

4. United Nations Office for Disaster Risk Reduction, Sendai Framework for Disaster Risk Reduction 2015-2030, 2015.

Sample Course Level Assessment Questions

Course Outcome 1 (CO1):

1. What is the mechanism by which stratospheric ozone protects earth from harmful UVrays?
2. What are disasters? What are their causes?
3. Explain the different types of cyclones and the mechanism of their formation
4. Explain with examples, the difference between hazard and risk in the context of disaster management
5. Explain the following terms in the context of disaster management (a) exposure (b) resilience (c) disaster risk management (d) early warning systems, (e) damage assessment (f) crisis counselling (g) needs assessment

Course Outcome 2 (CO2):

1. What is hazard mapping? What are its objectives?
2. What is participatory hazard mapping? How is it conducted? What are its advantages?
3. Explain the applications of hazard maps
4. Explain the types of vulnerabilities and the approaches to assess them

Course Outcome 3 (CO3):

1. Explain briefly the concept of ‘disaster risk’
2. List the strategies for disaster risk management ‘before’, ‘during’ and ‘after’ a disaster

3. What is disaster preparedness? Explain the components of a comprehensive disaster preparedness strategy

Course Outcome 4 (CO4):

1. What is disaster prevention? Distinguish it from disaster mitigation giving examples
2. What are the steps to effective disaster communication? What are the barriers to communication?
3. Explain capacity building in the context of disaster management

Course Outcome 5 (CO5):

1. Briefly explain the levels of stakeholder participation in the context of disaster risk reduction
2. Explain the importance of communication in disaster management
3. Explain the benefits and costs of stakeholder participation in disaster management
4. How are stakeholders in disaster management identified?

Course Outcome 6 (CO6):

1. Explain the salient features of the National Policy on Disaster Management in India
2. Explain the guiding principles and priorities of action according to the Sendai Frameworkfor Disaster Risk Reduction
3. What are Tsunamis? How are they caused?
4. Explain the earthquake zonation of India

Model Question paper

PAGES:3

QP CODE:

Reg NO. : **Name_**

UNIVERSITY OF KERALA

FIFTH SEMESTER B.TECH DEGREE EXAMINATION, MONTH & YEAR

Course Code: MCN 301 Course

Name: Disaster Management

Max.Marks:100 Duration: 3 Hours

PART A

Answer all Questions. Each question carries 3 Marks

1. What is the mechanism by which stratospheric ozone protects earth from harmful UVrays?
2. What are disasters? What are their causes?
3. What is hazard mapping? What are its objectives?
4. Explain briefly the concept of 'disaster risk'
5. List the strategies for disaster risk management 'before', 'during' and 'after' a disaster
6. What is disaster prevention? Distinguish it from disaster mitigation giving examples
7. Briefly explain the levels of stakeholder participation in the context of disaster risk reduction
8. Explain the importance of communication in disaster management
9. What are Tsunamis? How are they caused?
10. Explain the earthquake zonation of India

Part B

Answer any one Question from each module. Each question carries 14 Marks

a. Explain the different types of cyclones and the mechanism of their formation [10]

b. Explain with examples, the difference between hazard and risk in the context ofdisaster management

[4]

OR

1. Explain the following terms in the context of disaster management [14]

(a) exposure (b) resilience (c) disaster risk management (d) early warning systems, (e) damage assessment (f) crisis counseling (g) needs assessment

a. What is participatory hazard mapping? How is it conducted? What are its advantages?

[8]

b. Explain the applications of hazard maps [6]

OR

2. Explain the types of vulnerabilities and the approaches to assess them [14]

3. a. Explain the core elements of disaster risk management [8]

b. Explain the factors that decide the nature of disaster response [6]

OR

4. a. What is disaster preparedness? Explain the components of a comprehensive disaster preparedness strategy [6]

b. Explain the different disaster response actions [8]

5. a. Explain the benefits and costs of stakeholder participation in disaster management [10]

b. How are stakeholders in disaster management identified? [4]

OR

6. a. What are the steps to effective disaster communication? What are the barriers to communication? [7]

b. Explain capacity building in the context of disaster management [7]

\

Explain the salient features of the National Policy on Disaster Management in India

[14]

OR

1. Explain the guiding principles and priorities of action according to the Sendai Frameworkfor Disaster Risk Reduction

Teaching Plan

	Module 1	**5 Hours**
1.1	Introduction about various Systems of earth, Lithosphere-composition, rocks, Soils; Atmosphere-layers, ozone layer, greenhouse effect, weather	1 Hour
1.2	Cyclones, atmospheric circulations, Indian Monsoon; hydrosphere-Oceans, inland water bodies; biosphere	1 Hour
1.3	Definition and meaning of key terms in Disaster Risk Reductionand Management- disaster, hazard,	1 Hour
1.4	Exposure, vulnerability, risk, risk assessment, risk mapping, capacity, resilience, disaster risk reduction, Disaster risk management, early warning systems	1 Hour
1.5	Disaster preparedness, disaster prevention, disaster, Mitigation, disaster response, damage assessment, crisis counselling, needs assessment.	1 Hour
	Module 2	**5 Hours**
2.1	Various Hazard types, Hazard mapping; Different types of Vulnerability types and their assessment	1 Hour
2.2	Vulnerability assessment and types, Physical and social vulnerability	1 Hour
2.3	Economic and environmental vulnerability, Core elements ofdisaster risk assessment	1 Hour
2.4	Components of a comprehensive disaster preparedness strategy approaches, procedures	1 Hour
2.5	Different disaster response actions	1 Hour
	Module 3	**5 Hours**
3.1	Introduction to Disaster risk management, Core elements of Disaster Risk Management	1 Hour
3.2	Phases of Disaster Risk Management, Measures for Disaster Risk Reduction	1 Hour
3.3	Measures for Disaster prevention, mitigation, and preparedness.	1 Hour

3.4	Disaster response- objectives, requirements. Disaster responseplanning; types of responses.	1 Hour
3.5	Introduction- Disaster Relief, Relief; international relief organizations.	1 Hour
	Module 4	**5 Hours**
4.1	Participatory stakeholder engagement	1 Hour
4.2	Importance of disaster communication.	1 Hour
4.3	Disaster communication- methods, barriers. Crisis counselling	1 Hour
4.4	Introduction to Capacity Building. Concept – Structural Measures,Non-structural Measures.	1 Hour
4.5	Introduction to Capacity Assessment, Capacity Assessment; Strengthening, Capacity for Reducing Risk	1 Hour
	Module 5	**5 Hours**
5.1	Introduction-Common disaster types in India.	1 Hour
5.2	Common disaster legislations in India on disaster management	1 Hour
5.3	National disaster management policy, Institutional arrangementsfor disaster management in India.	1 Hour
5.4	The Sendai Framework for Disaster Risk Reduction and targets	1 Hour
5.5	The Sendai Framework for Disaster Risk Reduction-priorities for action, guiding principles	1 Hour

ECL331	ANALOG INTEGRATED CIRCUITS AND SIMULATION LAB	CATEGORY	L	T	P	CREDIT
		PCC	0	0	3	2

Preamble: This course aims to (i) familiarize students with the Analog Integrated Circuits and Design and implementation of application circuits using basic Analog Integrated Circuits (ii) familiarize students with simulation of basic Analog Integrated Circuits.

Prerequisite: ECL202 Analog Circuits and Simulation Lab

Course Outcomes: After the completion of the course the student will be able to

CO 1	Use data sheets of basic Analog Integrated Circuits and design and implement application circuits using Analog ICs.
CO 2	Design and simulate the application circuits with Analog Integrated Circuits using simulation tools.
CO 3	Function effectively as an individual and in a team to accomplish the given task.

Mapping of course outcomes with program outcomes

	PO1	PO 2	PO3	PO 4	PO5	PO 6	PO7	PO8	PO9	PO 10	PO 11	PO 12
CO1	3	3	3						2			2
CO2	3	3	3	2	3				2			2
CO3	2	2	2		2				3	2		3

"The COs and CO- PO map shall be considered as suggestive only"

Assessment
Mark distribution

Total Marks	CIE	ESE	ESE Duration
150	75	75	3 hours

Continuous Evaluation Pattern

Attendance : 15 marks
Continuous Assessment : 30 marks
Internal Test (Immediately before the second series test) :30 marks

End Semester Examination Pattern: The following guidelines should be followed regarding awardof marks

(a) Preliminary work : 15 Marks

(b) Implementing the work/Conducting the experiment : 10 Marks

(c) Performance, result and inference (usage of equipments and trouble shooting): 25 Marks

(d) Viva voce : 20 marks

(e) Record : 5 Marks

General instructions: End-semester practical examination is to be conducted immediately after the second series test covering entire syllabus given below. Evaluation is to be conducted under the equal responsibility of both the internal and external examiners. The number of candidates evaluated per day should not exceed 20. Students shall be allowed for the examination only on submitting the duly certified record. The external examiner shall endorse the record.

Course Level Assessment Questions (Examples only)

Course Outcome 1 (CO1): Use data sheets of basic Analog Integrated Circuits and design and implement application circuits using Analog ICs.

1. Measure important opamp parameters of µA 741 and compare them with the data provided in the data sheet
2. Design and implement a variable timer circuit using opamp
3. Design and implement a filter circuit to eliminate 50 Hz power line noise.

Course Outcome 2 and 3 (CO2 and CO3): Design and simulate the application circuits with Analog Integrated Circuits using simulation tools.

1. Design a precission rectifier circuit using opamps and simulste it using SPICE
2. Design and simulate a counter ramp ADC

List of Experiments

I. Fundamentals of operational amplifiers and basic circuits [Minimum seven experiments are to be done]

1. Familiarization of Operational amplifiers - Inverting and Non inverting amplifiers, frequency response, Adder, Integrator, Comparators.

2. Measurement of Op-Amp parameters.

3. Difference Amplifier and Instrumentation amplifier.

4. Schmitt trigger circuit using Op–Amps.

5. Astable and Monostable multivibrator using Op-Amps.

6. Waveform generators using Op-Amps - Triangular and saw tooth

7. Wien bridge oscillator using Op-Amp - without & with amplitude stabilization.

8. RC Phase shift Oscillator.
9. Active second order filters using Op-Amp (LPF, HPF, BPF and BSF).
10. Notch filters to eliminate the 50Hz power line frequency.
11. Precision rectifiers using Op-Amp.

II. Application circuits of **555 Timer/565 PLL/ Regulator(IC 723) ICs** [Minimum three experiments are to be done]

1. Astable and Monostable multivibrator using Timer IC NE555
2. DC power supply using IC 723: Low voltage and high voltage configurations, Short circuit and Fold-back protection.
3. A/D converters- counter ramp and flash type.
4. D/A Converters - R-2R ladder circuit
5. Study of PLL IC: free running frequency lock range capture range

III. Simulation experiments [The experiments shall be conducted using SPICE]

1. Simulation of any three circuits from Experiments 3, 5, 6, 7, 8, 9, 10 and 11 of section I
2. Simulation of Experiments 3 or 4 from section II

Textbooks

1. D. Roy Choudhary, Shail B Jain, “Linear Integrated Circuits,”
2. M. H. Rashid, “Introduction to Pspice Using Orcad for Circuits and Electronics”, Prentice Hall

ECL333	DIGITAL SIGNAL PROCESSING LABORATORY	CATEGORY	L	T	P	CREDIT
		PCC	0	0	3	2

Preamble:

- The following experiments are designed to make the student do real time DSP computing.
- Dedicated DSP hardware (such as TI or Analog Devices development/evaluation boards) will be used for realization.

Prerequisites:

- ECT 303 Digital Signal Processing
- EST 102 Programming in C

Course Outcomes: The student will be able to

CO 1	Simulate digital signals.
CO 2	verify the properties of DFT computationally
CO 3	Familiarize the DSP hardware and interface with computer.
CO 4	Implement LTI systems with linear convolution.
CO 5	Implement FFT and IFFT and use it on real time signals.
CO 6	Implement FIR low pass filter.
CO 7	Implement real time LTI systems with block convolution and FFT.

Mapping of Course Outcomes with Program Outcomes

	PO 1	PO 2	PO 3	PO 4	PO 5	PO 6	PO 7	PO 8	PO 9	PO10	PO11	PO12
CO1	3	3	1	2	3	0	0	0	3	0	0	1
CO2	3	3	1	2	3	0	0	0	3	0	0	1
CO3	3	3	3	2	3	0	0	0	3	1	0	1
CO4	3	3	1	2	3	0	0	0	3	0	0	1
CO5	3	3	1	1	3	0	0	0	0	0	0	1
CO6	3	3	1	1	3	0	0	0	0	0	0	1
CO7	3	3	1	3	3	0	0	0	3	3	0	0

"The COs and CO- PO map shall be considered as suggestive only"

Assessment Pattern

Mark Distribution:

Total Mark	CIE	ESE
150	50	100

Continuous Internal Evaluation Pattern:

Each experiment will be evaluated out of 50 credits continuously as

Attribute	Mark
Attendance	15
Continuous assessment	30
Internal Test (Immediately before the second series test)	30

End Semester Examination Pattern: The following guidelines should be followed regarding award of marks

Attribute	Mark
Preliminary work	15
Implementing the work/ Conducting the experiment	10
Performance, result and inference (usage of equipments and trouble shooting)	25
Viva voce	20
Record	5

Course Level Assessment Questions

CO1-Simulation of Signals

1. Write a Python/MATLAB/SCILAB function to generate a rectangular pulse.
2. Write a Python/MATLAB/SCILAB function to generate a triangular pulse.

CO2-Verfication of the Properties of DFT

1. Write a Python/MATLAB/SCILAB function to compute the N-point DFT

matrix and plot its real and imaginary parts.

2. Write a Python/MATLAB/SCILAB function to verify Parseval's theorem for $N = 1024$.

CO3-Familarization of DSP Hardware

1. Write a C function to control the output LEDs with input switches.
2. Write a C function to connect the analog input port to the output port and test with a microphone.

CO4-LTI System with Linear Convolution

1. Write a function to compute the linear convolution and download to the hardware target and test with some signals.

CO5-FFT Computation

1. Write and download a function to compute N point FFT to the DSP hardware target and test it on real time signal.
2. Write a C function to compute IFFT with FFT function and test in on DSP hardware.

CO6-Implementation of FIR Filter

1. Design and implement an FIR low pass filter for a cut off frequency of 0.1π and test it with an AF signal generator.

CO7-LTI Systems by Block Convolution

1. Implement an overlap add block convolution for speech signals on DSP target.

List of Experiments

(All experiments are mandatory.)

Experiment 1. Simulation of Signals Simulate the following signals using Python/ Scilab/MATLAB.

1. Unit impulse signal
2. Unit pulse signal
3. Unit ramp signal
4. Bipolar pulse
5. Triangular signal

Experiment 2. Verification of the Properties of DFT

- Generate and appreciate a DFT matrix.
  1. Write a function that returns the N point DFT matrix $\mathbf{V_N}$ for a given N.
  2. Plot its real and imaginary parts of $\mathbf{V_N}$ as images using *matshow* or *imshow* commands (in Python) for $N = 16$, $N = 64$ and $N = 1024$
  3. Compute the DFTs of 16 point, 64 point and 1024 point random sequences using the above matrices.
  4. Observe the time of computations for $N = 2^{\gamma}$ for $2 \le \gamma \le 18$. (You may use the *time* module in Python).
  5. Use some iterations to plot the times of computation against γ. Plot and understand this curve. Plot the times of computation for the *fft* function over this curve and appreciate the computational saving with FFT.
- Circular Convolution.
  1. Write a python function *circcon.py* that returns the circular convoluton of an N_1 point sequence and an N_2 point sequence given at the input. The easiest way is to convert a linear convolution into circular convolution with $N = max(N_1, N_2)$.
- Parseval's Theorem

  For the complex random sequences $x_1[n]$ and $x_2[n]$,

$$\sum_{n=0}^{N-1} x_1[n] x_2^*[n] = \frac{1}{N} \sum_{k=0}^{N-1} X_1[k] X_2^*[k]$$

1. Generate two random complex sequences of say 5000 values.
2. Prove the theorem for these signals.

Experiment 3. Familarization of DSP Hardware

1. Familiarization of the code composer studio (in the case of TI hard- ware) or Visual DSP (in the case of Analog Devices hardware) or any equivalent cross compiler for DSP programming.
2. Familiarization of the analog and digital input and output ports of the DSP board.
3. Generation and cross compilation and execution of the C code to con- nect the input digital switches to the output LEDs.
4. Generation and cross compilation and execution of the C code to con- nect the input analog port to the output. Connect a microphone, speak into it and observe the output electrical signal on a DSO and store it.
5. Document the work.

Experiment 4. Linear convolution

1. Write a C function for the linear convolution of two arrays.
2. The arrays may be kept in different files and downloaded to the DSP hardware.
3. Store the result as a file and observe the output.
4. Document the work.

Experiment 5. FFT of signals

1. Write a C function for N - point FFT.
2. Connect a precision signal generator and apply 1 mV , 1 kHz sinusoid at the analog port.
3. Apply the FFT on the input signal with appropriate window size and observe the result.
4. Connect microphone to the analog port and read in real time speech.
5. Observe and store the FFT values.
6. Document the work.

Experiment 6. IFFT with FFT

1. Use the FFT function in the previous experiment to compute the IFFT of the input signal.
2. Apply IFFT on the stored FFT values from the previous experiments and observe the reconstruction.
3. Document the work.

Experiment 7. FIR low pass filter

1. Use Python/scilab to implement the FIR filter response $h[n] = \frac{sin(\omega_c n)}{\pi n}$ for a filter size $N = 50$, $\omega_c = 0.1\pi$ and $\omega_c = 0.3\pi$.
2. Realize the hamming($w_H[n]$) and kaiser ($w_K[n]$) windows.
3. Compute $h[n]w[n]$ in both cases and store as file.
4. Observe the low pass response in the simulator.
5. Download the filter on to the DSP target board and test with 1 mV sinusoid from a signal generator connected to the analog port.
6. Test the operation of the filters with speech signals.
7. Document the work.

Experiment 8. Overlap Save Block Convolution

1. Use the file of filter coefficients From the previos experiment.
2.

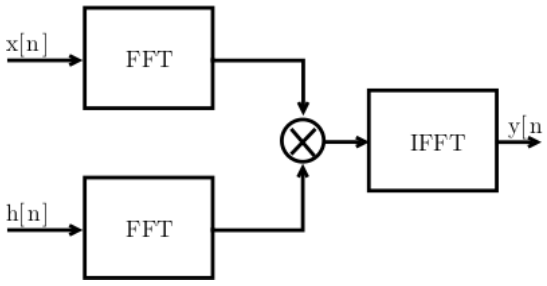

Realize the system shown below for the input speech signal $x[n]$.

3. Segment the signal values into blocks of length $N = 2000$. Pad the last

block with zeros, if necessary.

4. Implement the *overlap save* block convolution method
5. Document the work.

Experiment 9. Overlap Add Block Convolution

1. Use the file of filter coefficients from the previous experiment.
2. Realize the system shown in the previous experiment for the input speech signal $x[n]$.
3. Segment the signal values into blocks of length $N = 2000$. Pad the last block with zeros, if necessary.
4. Implement the *overlap add* block convolution method
5. Document the work.

Schedule of Experiments: Every experiment should be completed in three hours.

Textbooks

1. Vinay K. Ingle, John G. Proakis, "Digital Signal Processing Using MATLAB."
2. Allen B. Downey, "Think DSP: Digital Signal Processing using Python."
3. Rulph Chassaing, "DSP Applications Using C and the TMS320C6x DSK (Topics in Digital Signal Processing)"

SEMESTER V

MINOR

ECT381	EMBEDDED SYSTEM DESIGN	CATEGORY	L	T	P	CREDI T
		PCC	3	1	0	4

Preamble: This course aims to design an embedded electronic circuit and implement the same.

Prerequisite: ECT203 Logic Circuit Design, ECT206 Computer Architecture and Microcontrollers

Course Outcomes: After the completion of the course the student will be able to

CO 1 K2	Understand and gain the basic idea about the embedded system.
CO 2 K3	Able to gain architectural level knowledge about the system and hence to program an embedded system.
CO 3 K3	Apply the knowledge for solving the real life problems with the help of an embedded system.

Mapping of course outcomes with program outcomes

	PO 1	PO 2	PO 3	PO 4	PO 5	PO 6	PO 7	PO 8	PO 9	PO 10	PO 11	PO 12
CO 1	3	3	2		1			2				2
CO 2	3	3	3		3			2				2
CO 3	3	3	3		3			2	3			2

"The COs and CO- PO map shall be considered as suggestive only"

Assessment Pattern

Bloom's Category	Continuous Assessment Tests		End Semester Examination
	1	2	
Remember K1	10	10	10
Understand K2	20	20	20
Apply K3	20	20	70
Analyse			
Evaluate			
Create			

Mark distribution

Total Marks	CIE	ESE	ESE Duration
150	50	100	3 hours

Continuous Internal Evaluation Pattern:

Attendance : 10 marks
Continuous Assessment Test (2 numbers) : 25 marks
Assignment/Quiz/Course project : 15 marks

End Semester Examination Pattern: There will be two parts; Part A and Part B. Part A contain 10 questions with 2 questions from each module, having 3 marks for each question. Students should answer all questions. Part B contains 2 questions from each module of which student should answer any one. Each question can have maximum 2 sub-divisions and carry 14 marks.

Course Level Assessment Questions

Course Outcome 1 (CO1) : Understand the embedded system fundamentals and system design (K1).

1. Give the challenges of embedded computing..
2. Give the structural description of embedded system.
3. What are the phases of EDLC?

Course Outcome 2 (CO2): Understand the peripheral devices and their interfacing with the processor. (K2)

1. Compare and contrast the PCI bus and PCI-X bus.
2. How the ROM memories are classified? Explain.
3. How the peripheral devices are connected with processors?

Course Outcome 3 (CO3): To write programs using high level languages for embedded systems. (K3)

1. Write an embedded C program for sorting 64 numbers stored in memory locations and find the smallest and largest number.
2. How the functions are called by using pointers in embedded 'C' ? Discuss with the help of examples.
3. Give the features of Object Oriented Programming.

Course Outcome 4 (CO4): To understand the ARM processor architecture and pipeline processor organization. (K2)

1. Give the architecture of the ARM processor and explain the registres.
2. Explain the pipelined architecture of ARM processor.
3. Write an ARM assembly language program to print the sum of two numbers.

Course Outcome 5 (CO5): To write programs in assembly and high level languages for ARM processor. (K3)

1. Write a note on Thumb single register in ARM processor.
2. Briefly discuss about the Advanced Microcontroller Bus Architecture (AMBA).
3. What are the data types supported by ARM programming high level languages.

SYLLABUS

Module 1 : Introduction to Embedded Systems(08 Hours)

Complex Systems and Microprocessors

Embedding Computers, Characteristics of Embedded Computing Applications, Application of Microprocessors, The Physics of Software, Challenges in Embedded Computing System, Characteristics and quality attributes of an embedded system, Performance in Embedded Computing

The Embedded System Design Process

Requirements, Specification , Architecture Design, Designing Hardware and Software Components and System Integration.

Formalisms for System Design

Structural Description, Behavioral Description, An embedded system design example.

Embedded product development cycle (EDLC)

Different phases of EDLC and EDLC models

Module 2 : Embedded system interfacing and peripherals (09Hours)

Communication devices

Serial Communication Standards and Devices - UART, HDLC and SPI. Serial Bus Protocols - I^2C Bus, CAN Bus and USB Bus, Parallel communication standards-ISA, PCI and PCI-X Bus.

Memory

Memory devices and systems :– ROM-Flash, EEPROM: RAM-SRAM, DRAM, Cache memory, memory mapping and addresses, memory management unit– DMA .

I/O Device

Interrupts:-Interrupt sources, recognizing an interrupt, ISR – Device drivers for handling ISR, Shared data problem, Interrupt latency.

Module 3 : Embedded Programming(11 Hours)

Programming languages:- Assembly Languages, High level languages, Embedded C, Object oriented programming, C++, JAVA.

Embedded C programming:- Keywords and Identifiers, Data Types, Storage Class, operators, branching, looping, arrays, pointers, characters, strings, functions, function pointers, structures, unions, pre-processors and macros, constant declaration, volatile type qualifier, delay generation, infinite loops, bit manipulation, ISR, direct memory allocation

Module 4 : ARM Processor fundamentals (07 Hours)

ARM Processor architecture:-The Acorn RISC Machine- Architectural inheritance, The ARM programmer's model, ARM development tools.

ARM Assembly Language Programming:-Data processing instructions, Data transfer instructions, Control flow instructions, writing simple assembly language programs.

ARM Organization and Implementation:-3 stage pipeline ARM organization, 5-stage pipeline ARM organization, ARM instruction execution, ARM implementation, The ARM coprocessor interface

Module 5: ARM Programming (10 Hours)

Architectural Support for High Level Languages :-Abstraction in software design, Data types, Floating-point data types, The ARM floating-point architecture, Expressions, Conditional statements, Loops, Functions and procedures, Use of memory, Run-time environment.

The Thumb Instruction Set :-The Thumb bit in the CPSR, The Thumb programmer's model, Thumb branch instructions, Thumb software interrupt instruction, Thumb data processing instructions, Thumb single register data transfer instructions, Thumb multiple register data transfer instructions, Thumb breakpoint instruction, Thumb implementation, Thumb applications.

Architectural Support for System Development:- The ARM memory interface, The Advanced Microcontroller Bus Architecture (AMBA).

Text Books

1. Raj kamal, Embedded Systems Architecture, Programming and Design, TMH, 2003
2. K.V. Shibu, Introduction to Embedded Systems, 2e, McGraw Hill Education India, 2016.

3. Wayne Wolf, Computers as Components: Principles of Embedded Computing System Design, Morgan Kaufman Publishers - Elsevier 3ed, 2008
4. Steve Furber, ARM system-on-chip architecture, Addison Wesley, Second Edition, 2000

Reference Books

1. David E. Simon, An Embedded Software Primer, Pearson Education Asia, First Indian Reprint 2000.
2. Steve Heath, Embedded Systems Design, Newnes – Elsevier 2ed, 2002
3. Andrew N. Sloss, Dominic Symes, Chris Wright, ARM System Developer's Guide Designing and Optimizing System Software, Morgan Kaufmann Publishers 2004
4. Frank Vahid and Tony Givargis, Embedded Systems Design – A Unified Hardware / Software Introduction, John Wiley, 2002.
5. Tammy Noergaard, Embedded Systems Architecture, A Comprehensive Guide for Engineers and Programmers, Newnes – Elsevier 2ed, 2012
6. Iyer - Embedded Real time Systems, 1e, McGraw Hill Education New Delhi, 2003
7. Lyla B. Das, Embedded Systems: An Integrated Approach, 1/e , Lyla B. Das, Embedded Systems, 2012

Course Contents and Lecture Schedule

No	Topic	No. of Lectures
1	**Introduction to Embedded Systems**	
1.1	Complex Systems and Microprocessors	3
1.2	The Embedded System Design Process	1
1.3	Formalisms for System Design	2
1.4	Embedded product development cycle (EDLC)	2
2	**Embedded system interfacing and peripherals**	
2.1	Communication devices	3
2.2	Memory	3
2.3	I/O Device	3
3	**Embedded Programming**	
3.1	Programming languages	1
3.2	Embedded C programming	10
4	**ARM Processor**	
4.1	ARM Processor architecture	2
4.2	ARM Assembly Language Programming	3
4.3	ARM Organization and Implementation	2
5	**ARM Programming**	
5.1	Architectural Support for High-Level Languages	4
1	The Thumb Instruction Set	4
5.3	Architectural Support for System Development	2

Simulation Assignments:

1. At least one assignment should be of programming (Both assembly and C languages) of embedded processor with simulation tools like Keil, Eclipse.
2. Another assignment should be an embedded system design mini project like, Programming assignments can be the following
   a) Print "HELLO WORLD" or any text, b)Data transfer, copy operations c)Arithmetic operations d)Sorting operations, e)Input/output control, f)Programs using functions, g) Interrupts and ISR h) controller design
3. Mini project can be done in the following areas.
   a) Elevator controller design (b) Chocolate vending machine design (c) Industrial controller using sensors (d) IOT applications using sensors, communication devices and actuators

Model Question paper

UNIVERSITY OF KERALA

FIFTH SEMESTER B.TECH DEGREE EXAMINATION, (**Model Question Paper)**

Course Code: ECT381

Course Name: EMBEDDED SYSTEM DESIGN

Max. Marks: 100 Duration: 3 Hours

PART A

(Answer for all questions. Each Question Carries 3 marks)

1. Define an embedded system
2. Write any three challenges of embedded system design
3. Explain how an RS232 device is interfaced to a processor
4. What is interrupt latency?
5. What are the differences between assembly level language and high level language?
6. What is the difference between macros and functions?
7. Write the contents of CPSR register of ARM processor and their use.
8. Draw the five stage pipeline architecture of ARM processor
9. What is the use of thumb instruction set in ARM processor?
10. Write a note on ARM memory interface. [10 X 3 = 30 Marks]

PART – B

(Answer one question from each module; each question carries 14 Marks)

Module – I

11. a). What are the characteristics of an embedded system? Explain. [07 Marks]
b). Explain the different phases of EDLC. [07 Marks]

OR

(a) Write different steps involved in the embedded system design process. [07Marks]
(b) Explain the structural description of embedded system design. [07 Marks]

Module – II

12. (a) What is serial and parallel port communication? Explain with the help of necessary diagrams. [07 Marks]
(b) What is interrupt? How interrupts are handled in a processor? Explain ISR.[07 Marks]

OR

13. (a) With the help of a diagram show how ROM and RAM are interfaced to a processor. Explain the read/write processes. [07 Marks]
(b) Explain how a memory management unit is used in a processor. What are its uses? What is DMA? [07 Marks]

Module – III

14. (a) What are the advantages and disadvantage of object oriented programming like C++ and Java. [07 Marks]
(b) Write an embedded C program for adding 64 numbers stored in memory locations and find the average of the same. [07 Marks]

OR

15. (a) What is pre-processor directive? How is a pre-processor directive instruction differentiated from normal program code? What are the different types of pre-processor directives available in 'Embedded C'? [07 Marks]
(b) Write an embedded C program to perform addition, subtraction, multiplication and division operations of 2 numbers stored in specific memory locations using a mode control . [07 Marks]

Module – IV

16. (a) Write a note on ARM processor architecture and its registers. [07 Marks]
    (b) Write a note on data processing and data transfer instructions with the help of examples. [07 Marks]

OR

17. (a) What is pipelined architecture? Explain how an ARM instruction is executed in a five stage pipeline processor with the help of an example. [08 Marks]
    (b) Write an ARM assembly language program to print text string "Hello World" .[06Marks]

Module – V

18. (a) Explain ARM floating point architecture and discuss how floating point numbers are handled. [07 Marks]
    (b) Write a note on Thumb single register and multiple register data transfer instructions with the help of examples. [07 Marks]

OR

19. (a) What is Thumb instruction set? Why it is used? Explain Thumb programmers model. [07 Marks]
    (b) Draw the block diagram of AMBA architecture. What are the different types of buses used in this architecture? [07 Marks]

ECT383	COMMUNICATION SYSTEMS	CATEGORY	L	T	P	CREDIT
		VAC	3	1	0	4

Preamble: The objective of this course to get awareness about various communication systems using in practice.

Prerequisite: NIL

Course Outcomes: After the completion of the course the student will be able to

CO1	Explain the components required for an Optical Communication Systems
CO2	Discuss the principle involved in RADAR and Navigation
CO3	Explain the concept and subsystems for Cellular Communication networks
CO4	Outline the requirement for Satellite communication systems
CO5	Discuss the role of different layers in TCP/IP protocol stack in communication networks

Mapping of course outcomes with program outcomes

	PO1	PO2	PO3	PO4	PO5	PO6	PO7	PO8	PO9	PO10	PO11	PO12
CO1	3	3										
CO2	3	3										
CO3	3	3										
CO4	3	3										
CO5	3	3										
CO6	3	3										

"The COs and CO- PO map shall be considered as suggestive only"

Assessment Pattern

Bloom's Category	Continuous Assessment Test		End Semester Examination
	1	2	
Remember, K1	10	10	10
Understand, K2	20	20	40
Apply, K3	20	20	50
Analyze			
Evaluate			
Create			

Mark Distribution

Total Marks	CIE	ESE	ESE Duration
150	50	100	3 hours

Continuous Internal Evaluation Pattern:
Attendance : 10 marks
Continuous Assessment Test (2 numbers) : 25 marks
Assignment/Quiz/Course project : 15 marks

End Semester Examination Pattern: There will be two parts; Part A and Part B. Part A contain 10 questions with 2 questions from each module, having 3 marks for each question. Students should answer all questions. Part B contains 2 questions from each module of which student should answer any one. Each question can have maximum 2 sub-divisions and carry 14 marks.

Course Level Assessment Questions

Course Outcome 1 (CO1): Explain the components required for an Optical Communication Systems

1. Explain the block diagram for Optical Communication Systems
2. Distinguish between step index and graded index fiber
3. Explain various attenuations occurring in optical fiber

Course Outcome 2 (CO2): Discuss the principle involved in RADAR and Navigation

1. Explain Radar range equation and how the range of a radar system is increased?
2. Explain the block diagram for pulsed radar system
3. Explain Instrument landing system

Course Outcome 3 (CO3): Explain the concept and subsystems for Cellular Communication networks

1. What is frequency reuse?
2. Explain the principle of multicarrier communication
3. Explain GSM architecture

Course Outcome 4 (CO4): Outline the requirement for Satellite communication systems

1. Explain the block diagram for satellite uplink
2. What are geostationary satellites?
3. Explain various satellite orbits

Course Outcome 5 (CO5): Discuss the issues, challenges and architecture for various wireless ad hoc networks

1. Explain the issues and challenges of Wireless Ad Hoc Networks
2. What is 6LoWPAN?
3. Explain the function of each layer of TCP/IP protocol stack

Syllabus

Module 1 (Optical Communication)

Optical Communication System – Block Diagram – Advantages Of Optical Fiber Communication Systems – Principles Of Light Transmission In A Fiber Using Ray Theory – Single Mode Fibers, Multimode Fibers – Step Index Fibers, Graded Index Fibers (Basic Concepts Only) – Attenuation In Optical Fibers – Absorption Losses, Scattering Losses, Bending Losses, Core And Cladding Losses. **Optical transmitters**: LED and semiconductor LASER, characteristics, transmitter design. **Optical receivers**: Common photo detectors. Receiver design

Module 2 (Radar and Navigation)

Basic Radar System– Applications – Radar Range Equation (Qualitative Treatment Only) – Factors Influencing Maximum Range – Basic Pulsed Radar System – Block Diagram – Display Methods- A - Scope, PPI Display - Instrument Landing System – Ground Controlled Approach System.

Module 3 (Cellular Communication)

Cellular Communication, Hand off, Frequency Reuse, Principles of Multicarrier communication, Multiple Access techniques, CDMA Systems: General aspects of CDMA cellular systems, IS-95 standard, Downlink and uplink, GSM standard and service aspects – GSM architecture, Evolution to Third Generation systems, WCDMA and CDMA-2000 standards,4G, 5G

Module 4 (Satellite Communication)

Basic concept of satellite communication, Keppler's law, Satellite orbits, Geosynchronous satellites, Active and Passive satellite, Block diagram for Satellite uplink, Transponder and earth station receiver

Module 5 (Data Communication and Networks)

Study of OSI and TCP/IP protocol suit: The Model, Functions of each layer, TCP/IP Protocol Suites. Wireless Ad Hoc Networks: Issues and Challenges, Wireless Sensor Networks: Architecture, Data dissemination, Data gathering, MAC Protocols, Location discovery, Quality of a sensor network 6LoWPAN

Textbooks

1. Electronic communication system fundamentals Wayne Tomasi, Pearson Education.
2. Data Communication and Networking by Behrouz A. Forouzan (Fourth Edition), Tata McGraw Hill

References

1. Wireless communication principles and practice T S Rappaport, Pearson Education.
2. G. E. Keiser – Optical Fibre Communication – Mc Graw Hill Publication.
3. D. C. Agarwal – Satellite Communication – Khanna Publications

4. Jochen Schiller - Mobile Communications- Pearson Education
5. Siva ram Murthy, B S Manoj- Ad Hoc Wireless Networks – Prentice Hall

Course Contents and Lecture Schedule

Sl No	Topic	No.of Lecture hours
1.1	**Module 1** Optical Communication System – Block Diagram – Advantages Of Optical Fiber Communication Systems – Principles Of Light Transmission In A Fiber Using Ray Theory – Single Mode Fibers, Multimode Fibers – Step Index Fibers, Graded Index Fibers (Basic Concepts Only) – Attenuation In Optical Fibers – Absorption Losses, Scattering Losses, Bending Losses, Core And Cladding Losses.	4
1.2	**Optical transmitters**: LED and semiconductor LASER, characteristics, transmitter design. **Optical receivers**: Common photo detectors. Receiver design	4
2.1	**Module 2** Basic Radar System– Applications – Radar Range Equation (Qualitative Treatment Only) – Factors Influencing Maximum Range – Basic Pulsed Radar System – Block Diagram – Display Methods- A - Scope, PPI Display	4
2.2	Instrument Landing System – Ground Controlled Approach System.	3
3.1	**Module 3** Cellular Communication, Hand off, Frequency Reuse, Principles of Multicarrier communication, Multiple Access techniques, CDMA Systems: General aspects of CDMA cellular systems, IS-95 standard, Downlink and uplink	5
3.2	GSM standard and service aspects – GSM architecture, Evolution to Third Generation systems, WCDMA and CDMA-2000 standards,4G, 5G	5
4.1	**Module 4** Basic concept of satellite communication, Keppler's law, Satellite orbits, Geosynchronous satellites	3
4.2	Active and Passive satellite, Block diagram for Satellite uplink, Transponder and earth station receiver	4
5.1	**Module 5** Study of OSI and TCP/IP protocol suit: The Model, Functions of each layer, TCP/IP Protocol Suites.	4
5.2	Issues and challenges in Wireless Ad Hoc Networks, Vehicular Ad Hoc Networks	2
5.3	Wireless Sensor Networks: Architecture, Data dissemination, Data gathering, MAC Protocols, Location discovery, Quality of a sensor network, 6LoWPAN	5

Sample Assignments

1. Explain the block diagram for optical communication systems
2. Write Radar range equation
3. Distinguish between A scope display and PPP display
4. Distinguish between step index and graded index fiber
5. Write Kepler's law for planetary motion

UNIVERSITY OF KERALA

FIFTH SEMESTER B.TECH. DEGREE EXAMINATION

ECT 383: Communication Systems

Max. Marks: 100 Duration: 3hours

PART A

(Answer all questions. Each question carries 3 marks each.)

1. Compare the advantages and disadvantages of fiber-optic cables and metallic cables
2. Define Numerical Aperture
3. Write the RADAR range equation
4. Explain the principle of A-scope display
5. Why a honeycomb pattern was is selected for cell area?
6. Distinguish between soft handoff and hard handoff
7. Define Apogee and Perigee
8. Define look angles, angle of elevation and azimuth
9. List the challenges of wireless ad hoc networks
10. Explain 3-way handshaking

PART B

(Answer any one question from each module. Each question carries 14 marks.)

Module 1

11. (a) Explain different losses in Optical Fiber cable
    (b) Explain the operation of LED
12. (a)Explain the block diagram for Optical Fiber Communication
    (b) Explain the function of photodiode

Module 2

13. Explain the block diagram for pulsed RADAR
14. Explain the principle of PPI display

Module 3

15. Explain the architecture for GSM
16. Explain block diagram for CDMA system

Module 4

17. Explain Kepler's law of planetary motion
18. Explain the block diagram for satellite transponder

Module 5

19. Explain the role of each layer in TCP/IP protocol stack
20. Explain various data dissemination protocols used in wireless sensor networks

ECT385	TOPICS IN DIGITAL IMAGE PROCESSING	CATEGORY	L	T	P	CREDIT
		VAC	3	1	0	4

Preamble: This course aims to develop the skills for methods of various transformation and analysis of image enhancement, image reconstruction, image compression, image segmentation and image representation.

Prerequisite: ECT286 Introduction to Digital Signal Processing

Course Outcomes: After the completion of the course the student will be able to

CO 1	Analyze the various concepts and restoration techniques for image processing
CO 2	Differentiate and interpret the various image enhancement techniques
CO 3	Illustrate image segmentation algorithm
CO 4	Analyse basic image compression techniques

Mapping of course outcomes with program outcomes

	PO 1	PO 2	PO 3	PO 4	PO 5	PO 6	PO 7	PO 8	PO 9	PO 10	PO 11	PO 12
CO 1	3	3	2		1							2
CO 2	3	3	2		1							2
CO 3	3	3	3		1							2
CO 4	3	3	3		1							2

"The COs and CO- PO map shall be considered as suggestive only"

Assessment Pattern

Bloom's Category		Continuous Assessment Tests		End Semester Examination
		1	2	
Remember	K1	10	10	10
Understand	K2	20	20	20
Apply	K3	20	20	70
Analyse	K4			
Evaluate				
Create				

Mark distribution

Total Marks	CIE	ESE	ESE Duration
150	50	100	3 hours

Continuous Internal Evaluation Pattern:

Attendance	: 10 marks
Continuous Assessment Test (2 numbers)	: 25 marks
Assignment/Quiz/Course project	: 15 marks

End Semester Examination Pattern: There will be two parts; Part A and Part B. Part A contain 10 questions with 2 questions from each module, having 3 marks for each question. Students should answer all questions. Part B contains 2 questions from each module of which student should answer any one. Each question can have maximum 2 sub-divisions and carry 14 marks.

Course Level Assessment Questions

Course Outcome 1 (CO1): Analyze the various concepts and restoration techniques for image processing

1. For the given image check whether pixel P and Q have 8 connectivity .
2. Find filtered image using median filter.
3. Explain Weiner filtering.

Course Outcome 2 (CO2): Differentiate and interpret the various image enhancement techniques

1. Classify different image enhancement process. Differentiate between spatial domain and frequency domain techniques of image enhancement.
2. What is histogram equalisation? Briefly discuss the underlying logic behind histogram equalisation.
3. Apply mean and median filters over a given image.

Course Outcome 3 (CO3): Illustrate image segmentation algorithm

1. Name two basic approaches of image segmentation and mention their differences.
2. How can you decide optimal thresholds when the image contains a background and several foreground objects? Write down a corresponding algorithm.
3. Write down the region growing algorithm. What are its advantages and disadvantages.

Course Outcome 4 (CO4): Analyze basic image compression techniques

1. What do you mean by compression ratio? Do you consider that lower compression ratio ensures better images upon reproduction?
2. How can achievable compression ratio to be determined from image histogram?
3. Mention the steps of lossy and lossless JPEG compression

SYLLABUS

Module 1

Digital Image Fundamentals-Elements of visual perception, image sensing and acquisition, image sampling and quantization, basic relationships between pixels – neighborhood, adjacency, connectivity, distance measures.

Brightness, contrast, hue, saturation, mach band effect, Colour image fundamentals-RGB, CMY, HIS models, 2D sampling, quantization.

Module 2

Image Enhancement: Spatial domain methods: point processing-intensity transformations, histogram processing, image subtraction, image averaging, geometric transformation
Sharpening filters – first and second derivative, two-dimensional DFT and its inverse, frequency domain filters – low-pass and high-pass.

Module 3

Image segmentation: Classification of Image segmentation techniques, region approach, clustering techniques
Classification of edges, edge detection, Hough transform, active contour
Thresholding – global and adaptive

Module 4

Image restoration: Restoration Models, Linear Filtering Techniques: Inverse and Wiener, Non linear filtering: Mean, Median, Max and Min filters
Noise Models: Gaussian, Uniform, Additive, Impulse
Image restoration applications

Module 5

Image Compression- Need for compression, redundancy, classification of image compression schemes, Huffman coding, arithmetic coding
Redundancy–inter-pixel and psycho-visual; Lossless compression – predictive, entropy; Lossy compression- predictive and transform coding – DST, DCT, wavelet transform (basics only); Still image compression standards – JPEG and JPEG-2000

Text Books

1. Farid Gonzalez Rafel C, Digital Image Processing, Pearson Education, 2009
2. S Jayaraman, S Esakkirajan, T Veerakumar, Digital image processing ,Tata Mc Graw Hill, 2015

Reference Books

1. Jain Anil K, Fundamentals of digital image processing, PHI 1988
2. Kenneth R Castleman, Digital image processing, Pearson Education, 2/e, 2003
3. Pratt William K, Digital Image Processing, John Wiley,4/e, 2007.

Course Contents and Lecture Schedule

No.	Topic	No. of Lectures
1	**Introduction**	
1.1	Digital Image Fundamentals-Elements of visual perception, image sensing and acquisition	1
1.2	Image sampling and quantization, basic relationships between pixels – neighbourhood, adjacency, connectivity, distance measures	2
1.3	Brightness, contrast, hue, saturation, mach band effect	3
1.4	Impulse response and its relation with transfer function of linear systems. Block diagram representation and reduction methods	3
1.5	2D sampling, quantization	1
2	**Image Enhancement**	
2.1	Spatial domain methods: point processing-intensity transformations	1
2.2	Histogram processing, image subtraction, image averaging, geometric transformations	3
2.3	Sharpening filters	2
2.4	First and second derivative, two-dimensional DFT and its inverse, frequency domain filters – low-pass and high-pass	1
3	**Image segmentation:**	
3.1	Spatial domain methods: point processing-intensity transformations	3
3.2	Classification of Image segmentation techniques, region approach, clustering techniques	2
3.3	Classification of edges, edge detection, Hough transform, active contour	2
3.4	Thresholding – global and adaptive	3
4	**Image Restoration:**	
4.1	Restoration Models -Noise Models : Gaussian , Uniform, Additive, Impulse and Erlang	2
4.2	Linear Filtering Techniques : Inverse and Wiener	3
4.3	Non linear filtering: Mean, Median, Max and Min filters	2
4.3	Applications of Image restoration	1
5	**Image Compression-**	
5.1	Need for compression, redundancy,	1

5.2	classification of image compression schemes, Huffman coding, arithmetic coding	
5.3	Redundancy–inter-pixel and psycho-visual;	1
5.4	Lossless compression – predictive, entropy;	2
5.5	Lossy compression- predictive and transform coding DST, wavelet	2
5.6	Still image compression standards – JPEG and JPEG-2000	1

Simulation Assignments

The following simulation assignments can be done with Python/MATLAB/ SCILAB/LabVIEW

1 Simple Image Processing Operations

- Read a gray scale image like *Lena* or *ascent,* available in the platform.
- Print the pixel values in [O, 255] and appreciate them.
- Show the image.
- Observe the histogram of this image and appreciate it.
- Apply a nonlinear transformation such as logarithm of pixels and observe the changes in intensity due to compression/ expansion of pixel values.
- Plot the histogram of the transformed image over the previous histgram and appreciate the changes.
- Apply cropping to the image and observe the cropped values.
- transform the gray scale image to a binary image by setting all values above 127 to 255 and those below to O and observe the binary image.
- Read in a color image and separate the RGB channels and observe them in color separately.
- Apply the logarithmic transfomation to all channels separately and combined the transformed images to form a new color image and compare with the original color image.

2 Image Compression with Singular Value Decomposition

- Read in a gray scale and read the pixel values *(I)* into an array.
- Apply singular value decomposition of this array as

$$\tilde{I} = \sum_{i=0}^{Q} \lambda_i U_i V_i^T$$

- Plot the eiegn values and appreciate their fading in magnitude.
- Take the first Q = 10 eigen values and make the rest zero.
- Now reconstruct a compressed image for Q = 10, Q = 100 and appreciate the compression ratios.

Take a picture of your face and crop it ito suitable dimensions and apply the previous steps and observe the compression by SVD.

3 Filters for Noise Removal

- Read in a gray scale image and observe it.
- Add AWGN to it of known variance.
- Construct mean and median filters and apply on the noisy images and observe the removal of noise.
- Quantify the noise removal by computing the SNR and PSNR values as

$$SNR = 10\log_{10}\left[\frac{\sum_{n_1}\sum_{n_2} r^2[n_1,n_2]}{\sum_{n_1}\sum_{n_2}[r^2[n_1,n_2]-t^2[n_1,n_2]]}\right]$$

The peak value of the SNR is expressed as

$$PSNR = 10\log_{10}\left[\frac{\max\left(r^2[n_1,n_2]\right)}{\frac{1}{N_1N_2}\sum_{n_1}\sum_{n_2}[r^2[n_1,n_2]-t^2[n_1,n_2]]}\right]$$

where r denotes the reference image and t denotes the test image.

- Plot these values against different noise variances for mean and median filters and appreciate.

4 Gaussian Filter for Smoothing

- Read in a gray scale image and observe it.
- Realize a Gaussian kernel with impulse response

$$h = \frac{1}{273}\begin{bmatrix} 1 & 4 & 7 & 4 & 1 \\ 4 & 16 & 26 & 16 & 4 \\ 7 & 26 & 41 & 26 & 7 \\ 4 & 16 & 26 & 16 & 4 \\ 1 & 4 & 7 & 4 & 1 \end{bmatrix}$$

- Perfom the two-dimensional convolution and observe the smoothinng, Also observe the blurring.
- Make the image noisy and repeat the procedure.
- Assess the visual quality of the image after Gaussian smoothing by computing teh structural similarity index as

$$SSIM(\mathbf{x},\mathbf{y}) = \frac{(2\mu_x\mu_y + C_1)(2\sigma_{xy} + C_2)}{(2\mu_x^2 + 2\mu_y^2 + C_1)(2\sigma_x^2 + 2\sigma_y^2 + C_2)}$$

The parameters μ_x and μ_y are the means and σ_x^2 and σ_y^2 are the variances of x and y respectively. σ_{xy} is the covariance between x and y. C_1 and C_2 are non-zero constants included to avoid unstable results when $\sigma_x^2 + \sigma_y^2$ or $\mu_x^2 + \mu_y^2$ is very close to zero.

- One may take x as the input image and y as the filtered image and appreciate the performance of the filter.

5. Edge Detection Filter

- Read in a grayscale image.
- Construct a Laplacian filter with kernel

$$\begin{bmatrix} 0 & -1 & 0 \\ -1 & 4 & -1 \\ 0 & -1 & 0 \end{bmatrix}$$

- Apply Laplacian filter to the image and observe the edges.

- Test the invulnerability of edge detection to noise. Add noise to the signal of known variance and extract edges.
- Compute the crispness of the edges (1t,) with

$$\kappa = \frac{1}{N_1 N_2} \sum_{n_1} \sum_{n_2} \frac{|\sigma^2_{l[n_1,n_2]_{test}} - \sigma^2_{l[n_1,n_2]_{ref}}|}{\sigma^2_{l[n_1,n_2]_{ref}} \mu_{l[n_1,n_2]_{ref}}}$$

  where the reference image is the output of filter without noise and the test image is the one with noise.
- Plot κ, for different noise variances.
- Use the Gaussian kernel in Sec. 4 to perfom two dimnsion convolution an the image.
- Perform Laplacian filtering on the resultant image to perform Laplacian of Gaussian (LoG) filtering. Observe the edges detected.
- Compute κ, for different noise variances and compare the plots with those of Laplacian and understand the noise invulnerability of LoG filter.

6 Image Compression with DCT

- Read in a gray scale image.
- Apply type-II DCT and observe the coefficient.
- Make DCT coefficients that are less than 20% of the maximum equal to zero.
- Take inverse DCT and observe the image. Compute the compression ratio.
- Repeat for 30%, 40% and 50% values and observe the compressed image and the compression ratios.

SEMESTER V

HONOURS

ECT393	FPGA BASED SYSTEM DESIGN	CATEGORY	L	T	P	CREDIT
		VAC	3	1	0	4

Preamble: This course aims to develop the skill of FPGA based system design.

Prerequisite: ECT203 Logic Circuit Design

Course Outcomes: After the completion of the course the student will be able to

CO 1	Design simple digital systems with programmable logic devices
CO 2	Analyze the architecture of FPGA
CO 3	Analyze the design considerations of FPGA
CO4	Design simple combinational and sequential circuits using FPGA

Mapping of course outcomes with program outcomes

	PO 1	PO 2	PO 3	PO 4	PO 5	PO 6	PO 7	PO 8	PO 9	PO 10	PO 11	PO 12
CO 1	3	3			2							2
CO 2	3	3			2							2
CO 3	3	3			2							2
CO 4	3	3			2							2

"The COs and CO- PO map shall be considered as suggestive only"

Assessment Pattern

Bloom's Category		Continuous Assessment Tests		End Semester Examination
		1	2	
Remember	K1	10	10	10
Understand	K2	30	30	60
Apply	K3	10	10	30
Analyze	K4			
Evaluate				
Create				

Mark distribution

Total Marks	CIE	ESE	ESE Duration
150	**50**	**100**	**3 hours**

Continuous Internal Evaluation Pattern:

Attendance : 10marks
Continuous Assessment Test(2numbers) : 25marks
Assignment/Quiz/Course project : 15marks

End Semester Examination Pattern: There will be two parts; Part A and Part B. Part A contain 10 questions with 2 questions from each module, having 3 marks for each question. Students should answer all questions. Part B contains 2 questions from each module of which student should answer any one. Each question can have maximum 2 sub-divisions and carry 14 marks.

Course Level Assessment Questions

Course Outcome 1 (CO1): Design simple digital systems with programmable logic devices.

1. Design a decade counter using Verilog.
2. Implement a full adder using ROM

Course Outcome 2 (CO2): Analyze the architecture of FPGA

1. Compare coarse and fine grained FPGA.
2. Explain the architecture of logic block of FPGA

Course Outcome 3 (CO3): Analyze the design considerations of FPGA

1. What are the vendor specific issues in FPGA design.
2. Analyze Timing and Power dissipation in a typical FPGA.

Course Outcome 4 (CO4): Design simple combinational and sequential circuits using FPGA.

1. Implement a counter in Xilinx Virtex.
2. Explain how sequential circuit can be mapped into Xilinx Virtex LUT.

SYLLABUS

Module 1:

Introduction: Digital system design options and tradeoffs, Design methodology and technology overview, High Level System Architecture and Specification: Behavioral modelling and simulation, Hardware description languages (emphasis on Verilog), combinational and sequential design, state machine design, synthesis issues, test benches.

Module 2:

Programmable logic Devices: ROM, PLA, PAL, CPLD, FPGA Features, Limitations, Architectures and Programming. Implementation of MSI circuits using Programmable logic Devices.

Module 3:

FPGA architecture: FPGA Architectural options, granularity of function and wiring resources, coarse V/s fine grained, vendor specific issues (emphasis on Xilinx and Altera), Logic block architecture: FPGA logic cells, timing models, power dissipation I/O block architecture: Input and Output cell characteristics, clock input, Timing, Power dissipation.

Module 4:

Placement and Routing: Programmable interconnect - Partitioning and Placement, Routing resources, delays; Applications -Embedded system design using FPGAs, DSP using FPGAs.

Module 5:

Commercial FPGAs: Xilinx, Altera, Actel (Different series description only), Case study Xilinx Virtex: implementation of simple combinational and sequential circuits.

Text Books

1. FPGA-Based System Design Wayne Wolf, Verlag: Prentice Hall
2. Modern VLSI Design: System-on-Chip Design (3rd Edition) Wayne Wolf, Verlag

Reference Books

1. Field Programmable Gate Array Technology - S. Trimberger, Edr, 1994, Kluwer Academic
2. Digital Design Using Field Programmable Gate Array, P.K. Chan & S. Mourad, 1994, Prentice Hall
3. Field programmable gate array, S. Brown, R.J. Francis, J. Rose, Z.G. Vranesic, 2007, BS

Course Contents and Lecture Schedule

No	Topic	No. of Lectures
1	**Introduction**	
1.1	Digital system design options and tradeoffs	1
1.2	Design methodology and technology overview	2
1.3	High Level System Architecture and Specification: Behavioral modelling and simulation	2
1.4	Hardware description languages, combinational and sequential design	2
1.5	State machine design, synthesis issues, test benches.	2
2	**Programmable logic Devices**	
2.1	ROM, PLA, PAL, CPLD	3
2.2	FPGA Features, Limitations, Architectures and Programming.	2
2.3	Implementation of MSI circuits using Programmable logic Devices.	3
3	**FPGA architecture**	
3.1	FPGA Architectural options	1
3.2	Granularity of function and wiring resources, coarse V/s fine grained, vendor specific issues (emphasis on Xilinx and Altera)	3
3.3	Logic block architecture: FPGA logic cells, timing models, power dissipation	3
3.4	I/O block architecture: Input and Output cell characteristics, clock input, Timing, Power dissipation.	3
4	**Placement and Routing**	
4.1	Programmable interconnect - Partitioning and Placement	3
4.2	Routing resources, delays	3
4.3	Applications -Embedded system design using FPGAs, DSP using FPGAs	3
5	**Commercial FPGAs**	
5.1	Xilinx, Altera, Actel (Different series description only)	2
5.2	Case study Xilinx Virtex	4
5.3	Implementation of simple combinational and sequential circuits	3

Model Question paper

UNIVERSITY OF KERALA

FIFTH SEMESTER B.TECH DEGREE EXAMINATION, (**Model Question Paper)**

Course Code: ECT393

Program: Electronics and Communication Engineering

Course Name: FPGA Based System Design

Max.Marks: 100 Duration: 3Hours

PART A

Answer ALL Questions. Each Carries 3 mark.

1.	What are the synthesis issues in FPGA design.	K2
2	Describe FPGA design methodology.	K2
3	Differentiate PLA with PAL	K2
4	What are the limitations of FPGA.	K2
5	Compare coarse and fine grained FPGA architecture.	K2
6	What are the timing models in logic block architecture.	K2
7	List the applications of FPGA.	K2
8	Describe routing resources in FPGA routing.	K2
9	Describe how a combnational circuit can be mapped into Xilinx Virtex LUT.	K2
10	List different commercially available FPGAs.	K2

PART – B

Answer one question from each module; each question carries 14 marks.

Module – I

11. a)	Design a full adder using Verilog.	7	CO1	K3
11. b)	Explain behavioral modeling and simulation with an example.	7	CO1	K2
	OR			
12.a)	What is FSM? How it is used for FPGA.	7	CO1	K2
12.b)	Explain the purpose of test bench and how it is written in a HDL.	7	CO1	K2

Module – II

13 a)	Design the function F=XYZ'+Y' Z+X Y' using PLA	8	CO2	K3
13 b)	Compare CPLD with FPGA	6	CO2	K2
	OR			
14 a)	Implement the following Boolean function using PAL: F(w, x, y, z) = Σm (0, 2, 4, 10, 11, 12, 14, 15)m (0, 2, 4, 10, 11, 12, 14, 15)	8	CO2	K3
14 b)	Draw the structure of PAL and explain it.	6	CO2	K2

Module – III

15 a)	Draw and explain I/O block architecture of FPGA.	7	CO2	K2
15 b)	Draw and explain coarse grained FPGA architecture.	7	CO2	K2
	OR			
16 a)	Explain timing and power dissipation in Logic block and I/O block.	7	CO2	K2
16 b)	Draw and explain fine grained FPGA architecture.	7	CO2	K2

Module – IV

17 a)	Explain partitioning and placement processes in FPGA	8	CO4	K2
17 b)	Explain embedded system design using FPGAs	6	CO4	K2
	OR			
18 a)	Explain the delays associated with placement and routing	7	CO4	K2
18 b)	Explain DSP design using FPGAs	7	CO4	K2

Module – V

19 a)	With neat diagram explain the architecture of Xilinx Virtex IOB.	7	CO3	K2
19 b)	Design a four bit up counter with parallel load feature using Xilinx Virtex.	7	CO3	K3
	OR			
20 a)	Explain the mapping of combinational and sequential circuits using LUTs.	5	CO3	K3
20 b)	Explain the architecture of Xilinx Virtex CLB	9	CO3	K2

ECT395	DETECTION AND ESTIMATION THEORY	CATEGORY	L	T	P	CREDIT
		VAC	3	1	0	4

Preamble: This course aims to impart the fundamentals of detection and estimation theory in engineering applications

Prerequisite: MAT 101 Linear Algebra and Calculus
MAT 204 Probability, Random Process, and Numerical Methods
ECT 204 Signals and Systems

Course Outcomes: After the completion of the course the student will be able to

CO1 K2	Understand the fundamentals of statistical detection and estimation principles used in various engineering problems.
CO2 K3	Apply various types of statistical decision rules in engineering applications.
CO3 K3	Apply different types of estimation algorithms in engineering applications.

Mapping of course outcomes with program outcomes

	PO1	PO2	PO3	PO4	PO5	PO6	PO7	PO8	PO9	PO10	PO11	PO12
CO 1	3	3										2
CO 2	3	3										2
CO 3	3	3										2

"The COs and CO- PO map shall be considered as suggestive only"

Assessment Pattern

Bloom's Category	Continuous Assessment Tests		End Semester Examination
	1	2	
Remember			
Understand K2	30	30	60
Apply K3	20	20	40
Analyse			
Evaluate			
Create			

Mark distribution

Total Marks	CIE	ESE	ESE Duration
150	50	100	3 hours

Continuous Internal Evaluation Pattern:

Attendance	: 10 marks
Continuous Assessment Test (2 numbers)	: 25 marks
Assignment/Quiz/Course project	: 15 marks

End Semester Examination Pattern: There will be two parts; Part A and Part B. Part A contain 10 questions with 2 questions from each module, having 3 marks for each question. Students should answer all questions. Part B contains 2 questions from each module of which student should answer any one. Each question can have maximum 2 sub-divisions and carry 14 marks.

Course Level Assessment Questions

Course Outcome 1 (CO1): Understand the fundamentals of statistical detection and estimation principles used in various engineering problems. (K2)

1. Differentiate estimation and detection techniques.

2. Differentiate classical approach and bayesian approch in detection theory (or estimation).

3. Enumerate different applications which are using estimation and detection techniques.

4. Give the mathematical formulation of estimation and detection methods.

5. Draw receiver operating characteristics with all details

6. Give the significance of Bayes risk

7. How multiple hypothesis testing is done.

8. Give the significance of linear models in estimation and detection theory.

9. Significance of Cramer-Rao Lower Bound in estimation.

10. Differentiate MAP and ML methods in estimation (or detection).

Course Outcome 2 (CO2): Apply various types of statistical decision rules in engineering applications. (K3)

1. Describe Neyman-Pearson theorem (or Bayes risk or minimization of probability of error) and apply it to any binary hypothesis (eg. Signal in white Gaussian noise)

2. Derive/Obtain the matched filters for the detection of deterministic signals

3. Derive/Obtain the estimator-correlator for the detection of random signals

Course Outcome 3 (CO3): Apply different types of estimation algorithms in engineering applications. (K3)

1. Derive/Obtain the Minimum variance unbiased estimator (or best linear unbiased estimator) for any simple examples (eg. DC Signal in white Gaussian noise)
2. Derive/Obtain the Maximum likelihood estimator (or least squares estimator or minimum mean square error estimator) for any simple examples (eg. DC Signal in white Gaussian noise)
3. Using Bayesian approach, obtain an estimator for any simple examples.

SYLLABUS

Module 1 : Introduction to Detection and Estimation Theory

Fundamentals of detection theory, the mathematical detection problem. Fundamentals of estimation theory, the mathematical estimation problem. Review of Gaussian distribution. Application examples.

Module 2 : Statistical Detection Theory I

Hypothesis testing, classical approach, Neyman-Pearson theorem, likelihood ratio test, receiver operating characteristics, Bayesian approach, minimum probability of error, Bayes risk, multiple hypothesis testing.

Module 3 : Statistical Detection Theory II

Detection of deterministic signals, matched filters, detection of random signals, estimator-correlator, linear model, application examples.

Module 4 : Statistical Estimation Theory I

Minimum variance unbiased estimation, basics of Cramer-Rao Lower Bound, linear models, best linear unbiased estimation, application examples.

Module 5 : Statistical Estimation Theory II

Maximum likelihood estimation, least squares, Bayesian philosophy, minimum mean square error estimation, application examples.

Text Books

1. S.M. Kay, “Fundamentals of Statistical Signal Processing” Vol I: Estimation Theory, Pearson, 3/e, 2010.
2. S.M. Kay, “Fundamentals of Statistical Signal Processing” Vol II: Detection Theory, Pearson, 3/e, 2010.

Reference Books

1. H. L. Van Trees, “Detection, Estimation, and Modulation Theory”, Vol. I, John Wiley & Sons, 1968
2. Monson H. Hayes ,“Statistical Digital Signal Processing and Modelling" by, John Wiley & Sons, 2002.

Course Contents and Lecture Schedule

No	Topic	No. of Lectures
1	**Introduction to Detection and Estimation Theory**	
1.1	Fundamentals of detection theory, review of probability and random variable	2
1.2	The mathematical detection problem	2
1.3	Fundamentals of estimation theory	1
1.4	The mathematical estimation problem	2
1.5	Review of Gaussian distribution. Application examples.	2
2	**Statistical Detection Theory I**	
2.1	Hypothesis testing	2
2.2	Classical approach, Neyman-Pearson theorem	2
2.3	Likelihood ratio test, Receiver operating characteristics	2
2.4	Bayesian approach, minimum probability of error, Bayes risk	2
2.5	Multiple hypothesis testing.	1
3	**Statistical Detection Theory II**	
3.1	Detection of deterministic signals	1
3.2	Matched filters	2
3.3	Detection of random signals	2
3.4	Estimator-correlator	2
3.5	Linear model, application examples.	2
4	**Statistical Estimation Theory I**	
4.1	Minimum variance unbiased estimation	2
4.2	Basics of Cramer-Rao Lower Bound	2
4.3	Linear models	2
4.4	Best linear unbiased estimation	2
4.5	Application examples	1
5	**Statistical Estimation Theory II**	
5.1	Maximum likelihood estimation	2
5.2	Least squares solution	2
5.3	Bayesian philosophy	2
5.4	Minimum mean square error estimation	2
5.5	Application examples	1

Simulation Assignments (using MATLAB or Python)

1. Generate and familiarize PDF and CDF of Normal distribution.
2. Generate DC level in White Gaussian Noise.
3. Simulate a Neyman-Pearson Detector.
4. Simulate a Maximum Likelihood Estimator.
5. Simulate a Best Linear Unbiased Estimator.

MODEL QUESTION PAPER

UNIVERSITY OF KERALA FIFTH SEMESTER
B.TECH DEGREEEXAMINATION
ECT 395 - Detection and Estimation Theory

Max. Marks: 100 Duration: 3 hrs

PART A

*(Answer **all** questions. Each question carries 3 marks each).*

1. Enumerate different applications which are using estimation and detection techniques. (3)
2. Differentiate estimation and detection techniques. (3)
3. Differentiate classical approach and bayesian approch in detection theory. (3)
4. Give the mathematical formulation of detection methods. (3)
5. Draw receiver operating characteristics with all details (3)
6. Give the significance of Bayes risk (3)
7. Give the significance of linear models in estimation theory. (3)
8. Significance of Cramer-Rao Lower Bound in estimation. (3)
9. What is Minimum Variance Unbiased Estimation? (3)
10. Differentiate MAP and ML methods in estimation. (3)

PART B

*(Answer any **one** question from each module. Each question carries 14 marks each.)*

Note:

(1) Notation $x \sim N(\mu, \sigma^2)$ denotes x is normally distributed with mean μ and variance σ^2.
(2)Also, bold small letters indicate vectors and bold capital letters indicate matrices.

11. Obtain the mathematical formulation of estimation method with an example. (14)

OR

12 Using radar system as an example, differentiate estimation and detection techniques. (14)

.

13. Design Neyman-Pearson detector for the unknown level A in White Gaussian Noise with variance σ^2. (14)

OR

14. Describe the Bayesian approaches in the design of detectors. (14)

15. Obtain Matched Filter detector for N-sample deterministic signal in noise, $w[n] \sim N(0, \sigma^2)_n$ where $w[n]$'s are uncorrelated. (14)

OR

16. Describe estimator-correlator in the detection of random signals. (14)

17. Consider the multiple observations (14)

$$x[n] = A + w[n]; \quad n = 0, 1, \ldots, N-1$$

where $w[n] \sim N(0, \sigma^2)$. Determine CRLB for A?

OR

18. Derive the Best Linear Unbiased Estimator for the multiple observations (14)

$$x[n] = A + w[n]; \quad n = 0, 1, \ldots, N-1$$

where A is an unknown level to be estimated and $w[n]$ is White Noise with unspecified PDF and variance σ^2.

19. Derive the Maximum Likelihood Estimator for the multiple observations (14)

$$x[n] = A + w[n]; \quad n = 0, 1, \ldots, N-1$$

where A is an unknown level to be estimated and $w[n]$ is White Gaussian Noise with known variance σ^2.

OR

20. Prove that the optimal estimator which minimizes the Bayesian Mean Square Error is the mean of the posterior PDF. (14)

ECT397	COMPUTATIONAL TOOLS FOR SIGNAL PROCESSING	CATEGORY	L	T	P	CREDIT
		VAC	3	1	0	4

Preamble: This course aims to use the computational tools in signal processing to solve industry problems.

Prerequisite: ECL201 Scientific Computing Lab, ECT204 Signals and Systems, ECT303 Digital Signal Processing

Course Outcomes: After the completion of the course the student will be able to

CO 1	Compute posterior probability using pymc3 for practical applications
CO 2	Compute linear and logistic regression with pymc3
CO 3	Perform Bayesian analysis for practical applications.
CO 4	Implement Kalman filters
CO 5	Implement partcle fillters for practical applications

Mapping of course outcomes with program outcomes

	PO1	PO 2	PO 3	PO 4	PO 5	PO 6	PO 7	PO 8	PO 9	PO 10	PO 11	PO 12
CO 1	3	3			3							2
CO 2	3	3	2	3	3							2
CO 3	3	3	2	3	3	2						2
CO 4	3	3	2	3	3	2						2
CO 5	3	3	2	3	3	2						2

The COs and CO- PO map shall be considered as suggestive only”

Assessment Pattern

Bloom’s Category	Continuous Assessment Tests		End Semester Examination
	1	2	
Remember	10	10	20
Understand	30	30	60
Apply	10	10	20
Analyse			
Evaluate			
Create			

Mark distribution

Total Marks	CIE	ESE	ESE Duration
150	50	100	3 hours

Continuous Internal Evaluation Pattern:

Attendance : 10 marks
Continuous Assessment Test (2 numbers) : 25 marks
Assignment/Quiz/Course project : 15 marks

End Semester Examination Pattern: There will be two parts; Part A and Part B. Part A contain 10 questions with 2 questions from each module, having 3 marks for each question. Students should answer all questions. Part B contains 2 questions from each module of which student should answer any one. Each question can have maximum 2 sub-divisions and carry 14 marks.

Course Level Assessment Questions

Course Outcome 1 (CO1): Computing posterior probability with pymc3

1. Write Python code to compute the posterior distribution of a 10X10 Gaussian random data set.
2. Write Python functio to compute the autocorrelation of a 5X5 unform random data.

Course Outcome 2 (CO2): Compute linear and logistic regression with pymc3

1. Write a python code to design a regression model by coding setosa =0, versicolor =1, and virginica = 2 in IRIS data set.?
2. Write a python code usig pymc3 to estimate regression parameters using a simple linear model y~ax+b, where y is Normally distributed with mean ax+b and variance σ2

Course Outcome 3 (CO3): Perform Bayesian analysis for practical applications.

1. Write a python code using pymc3 to compute the bayes factor for the coin toss using a uniform prior beta(1,1) . Set p(heads)=0.5
2. Write a python code using pymc3 to implement a bauesian regression model with intercept1 and slope 3.Use posterior predictive checks to validate the model

Course Outcome 4 (CO4): Implement Kalman filters.

1. Write a python code to predict a random walk using discrete Bayes filter
2. Write a python code to track the movement of an accelerating aircraft using Kalman filter

Course Outcome 5 (CO5): Implement partcle fillters for practical applications

1. Write a python code using pymc3 to create a model that specifies the posterior probability of human sleeping pattern as a function of time using MCMC method.
2. Write a python code to track a robotic movement using Particle Filter

SYLLABUS

Module 1 Probabilistic Programming

Statistical Modelling using pymc3, Probability concepts, Bayes theorem, Bayesian Statistics and modelling, Modelling Coin flipping as Bayesian, Choosing the likelihood and prior, Posterior computation, Posterior predictive analysis, Posterior plots. Likelihood theory and Estimation

Module 2 Modelling Linear and Logistic Regression

Modelling Linear Regression, Polynomial Regression, Multiple Linear Regression,Logistic Regression, Poisson Regression using pymc3

Module 3 Bayesian Modelling

Bayesian analysis using pymc3, Posterior predictive checks, Model specifications using pymc3,Examples of Bayesian Analytics. Bayes factor, Sequential Monte carlo to compute Bayes factors, Recursive state estimation, Modeling functions using pymc3, Covariance functions and kernels, Bayesian Regression Models

Module 4 GH and Kalman Filter

GH filter, Choosing G and H factors, Simple simulation models using GH filters, Discrete Bayes Filter for predicting the random movement, Recursive estimation and prediction, Effect of noisy environment. Kalman filter- updation using measurements and observations, Kalman Gain calculation and Prediction, Process noise and Measurement noise. Kalman Filter Equations implementation in python.

Module 5 Particle Filter

Multivariate Kalman Filter-Modelling and Designing, Effect of Nonlinearity, Nonlinear Filters, Smoothing, Adaptive Filtering. Markov concepts, Monte carlo integration, Basics of Markov chain Monte Carlo, Implementation using filterpy module.Particle Filter algorithm and Implementation.

Textbooks and References

1. "Bayesian Analysis with python", Osvaldo Martin, PACKT Open Source Publishing
2. "Machine Learning: A Bayesian and Optimization Perspective",Sergios Theodoridis, Academic Press.
3. https://github.com/rlabbe/Kalman-and-Bayesian-Filters-in-Python
4. http://140.113.144.123/EnD108/Bayesian%20filtering-%20from%20Kalman%20filters%20to%20Particle%20filters%20and%20beyond.pdf
5. "Ipython Interactive Computing and Visualization Cookbook", Cyrille Rossant , PACKT Open Source Publishing
6. "Bayesian Signal Processing: Classical, Modern, and Particle Filtering Methods", James V. Candy, Wiley-IEEE Press

Course Contents and Lecture Schedule

No	Topic	No. of Lectures
1	**Probabilistic Programming**	
1.1	Statistical Modelling using pymc3, Probability concepts	2
1.2	Bayes theorem, Bayesian Statistics and modelling	2
1.3	Modelling Coin flipping as Bayesian, Choosing the likelihood and prior, Posterior computation,	2
1.4	Posterior predictive analysis, Posterior plots. Likelihood theory and Estimation	3
2	**Modelling Linear and Logistic Regression**	
2.1	Modelling Linear Regression	2
2.2	Polynomial Regression, Multiple Linear Regression	2
2.3	Logistic Regression, Poisson Regression using pymc3	4

3		**Bayesian Modelling**	
3.1		Bayesian analysis using pymc3, Posterior predictive checks, Modelspecifications using pymc3,Examples of Bayesian Analytics.	3
3.1		Bayes factor, Sequential Monte carlo to compute Bayes factors, Recursive state estimation, Modeling functions using pymc3, Covariance functions and kernels.	3
3.3		Bayesian Regression Models.	2
4		**GH and Kalman Filter**	
4.1		GH filter, Choosing G and H factors, Simple simulation models usingGH filters.	2
4.2		Discrete Bayes Filter for predicting the random movement, Recursiveestimation and prediction, Effect of noisy environment.	2
4.3		Kalman filter- updation using measurements and observations, KalmanGain calculation and Prediction, Process noise and Measurement noise. Kalman Filter Equations implementation in python.	4
5		**Particle Filter**	
5.1		Multivariate Kalman Filter - Modelling and Designing	2
5.2		Effectof Nonlinearity, Nonlinear Filters, Smoothing, AdaptiveFiltering.	2
5.3		Markov concepts, Monte carlo integration, Basics of Markov chainMonte Carlo	2
5.4		Implementation using filterpy module. Particle Filter algorithm and Implementation.	4

Simulation Assignments

1. Create a noisy measurement system. Design a g-h filter to filter out the noise and plot it. Write a code to filter 100 data points that starts at 5, has a derivative of 2, a noise scaling factor of 10, and uses g=0.2 and h=0.02. Set your initial guess for x to be 100.

2. Design a filter to track the position of a train. Its position is expressed as its position on the track in relation to some fixed point which we say is 0 km. I.e., a position of 1 means that the train is 1 km away from the fixed point. Velocity is expressed as meters per second. Measurement of position is doeonce per second, and the error is ± 500 meters.The train is currently at 23 kilometer, moving at 15 m/s,accelerating at 0.2 m/sec^2. Plot the results.

3. Using Discrete Bayes Filter, predict the movemet of a dog. The current position of the dog is 17 m. The epoch is 2 seconds long, and the dog is traveling at 15 m/s. Where will the dog be in two seconds?

4. Compute the statistics of a Gaussian function using filterpy() module

5. Design a Kalman filter to track the movement of a dog(parameters same as previous one) in a Noisy environment

6. Prove that the binomial and beta distributions are conjugate pairs with respect to the mean value.
7. Show that the conjugate prior of the multivariate Gaussian with respect to the precision matrix, Q, is a Wishart distribution.

8. Prove that if a probability distribution p satisfies the Markov condition, as implied by a BN, hen p is given as the product of the conditional distributions given the values of the parents.

9. Suppose that n balls are thrown independently and uniformly at random into n bins.

   (a) Find the conditional probability that bin 1 has one ball given that exactly one ball fell into the irst three bins.
   (b) Find the conditional expectation of the number of balls in bin 1 under the condition that bin 2 received no balls.
   (c) Write an expression for the probability that bin 1 receives more balls than bin 2.

Model Question Paper

UNIVERSITY OF KERALA

Fifth Semester B Tech Degree Examination

Course: ECT 397 Computational Tools for Signal Processing

Time: 3 Hrs **Max. Marks:100**

PART A

Answer All Questions

1	State Bayes theorem and explain the significance of the terms prior, likelihood and posterior.	(3)	K_2
2	Write Python code with pymc3 to realize a Bernoulli trial with $p(head) = 0.4$	(3)	K_3
3	Compare logistic and linear regression	(3)	K_2
4	Explain the concept of Poisson regression and logistic regression?	(3)	K_2
5	Write the significance of choosing conjugate priors in Bayesian analysis	(3)	K_2
6	Explain Schwarz Criterion.	(3)	K_1
7	Compare process noise and measurement noise in Kalman Filter.	(3)	K_2
8	Write the algorithm for GH filter design	(3)	K_3
9	Write a python code to compute relative error in the true value of π	(3)	K_3
10	Compare Nonlinear and Linear filters	(3)	K_2

PART B

Answer one question from each module. Each question carries 14 mark.

Module I

11(A)	Assume that you have a dataset with 100 data points of Gaussian distribution with a mean of 13 and standard deviation of 1.5. Using PyMC3, write Python code to compute: • The posterior distribution • The prior distribution • The posterior predictive distribution .	(8)	K_3
11(B)	Write a python code to find the Bayesian credible interval in the above question. How is it different from confidence interval.	(6)	K_3

OR

12(A)	Write a python code to evaluate the statistical correlation between variables in a 5×5 Gaussian random dataset.	(8)	K_3
12(B)	Show that $N(x \mid \mu, \Sigma)$ for known Σ is of an exponential form and that its conjugate prior is also Gaussian.	(6)	K_2

Module II

13(A)	Consider the linear model $y\ ax + b$ sampled from a probability distribution $y\ N(ax + b, \sigma^2)$. Use pymc3, write a python code to estimate the parameters a,b and σ.	(8)	K_3
13(B)	Assume that x_n, $n = 1, 2, ..., N$, are iid observations from a Gaussian distribution $N(\mu, \sigma^2)$. Obtain the MAP estimate of μ, if the prior follows the exponential distribution $p(\mu) = \lambda \exp(-\lambda\mu)$, $\lambda > 0$, $\mu >= 0$,	(6)	K_2

OR

14(A)	Write a python code to generate random dataset using a noisy linear process with intercept1 , slope 2 and noise variance of 0.5. Simulate 100 data points and write a code to fit a linear regression to the data	(8)	K_3
14(B)	Write the steps involved in multiple linear regression technique	(6)	K_2

Module III

15(A)	Write a python code to estimate the mean and standard deviation of a randomly generated gaussian data using SMC method in pymc3	(8)	K_3
15(B)	Explain how posterior predictive checks are used in validating a model using pymc3	(6)	K_2

OR

16(A)	Consider the linear model $y = \alpha + \beta * x$ sampled from a probability distribution $y \sim N(\alpha + \beta * x, \varepsilon)$. Use pymc3, write a python code to estimate the best values of α, β using Bayesian Linear Regression model. .	(8)	K_3
16(B)	Explain the steps involved in calculating Bayes factor in pymc3	(6)	K_2

Module IV

17(A)	Design an algorithm using Kalman filter to track a constant velocity aircraft in one dimension.	(8)	K_3
17(B)	Give a brief idea about recursive estimation technique.	(6)	K_2

OR

18(A)	Design an algorithm using Kalman filter to track an accelerating aircraft in one dimension.	(8)	K_3
18(B)	Explain the concept of Kalman filter gain factor.	(6)	K_2

Module V

19(A)	Describe the essential steps in the derivation of the Particle filter.	(8)	K_2
19(B)	Explain Sequntial Importance sampling algorithm?	(6)	K_2

OR

20(A)	Explain Multivariate Kalman Filter algorithm.	(8)	K_2
20(B)	Explain different resampling algorithms used in designing particle filter		